ÇıKARMA İşLEMLERINI YAPALıM.

5-3=

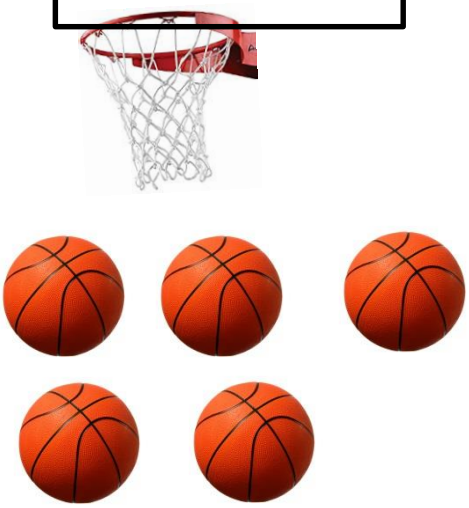

6-4=

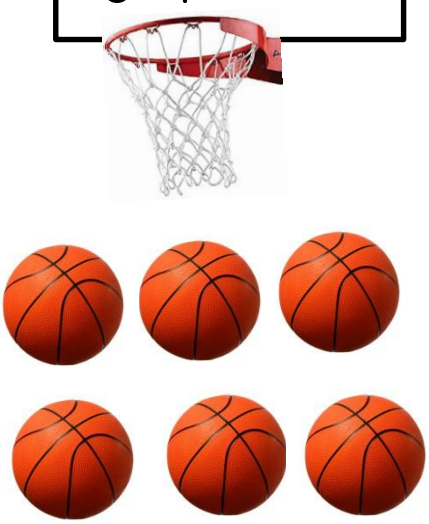

3-1=

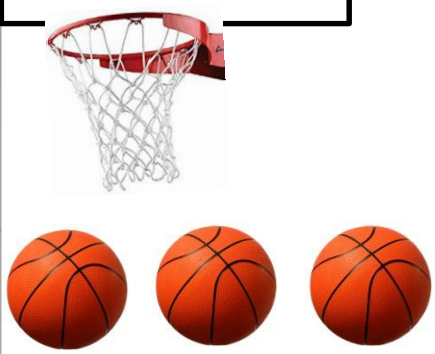

4-2=

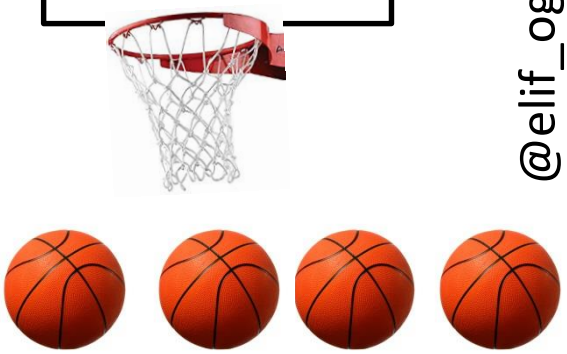

5-2=

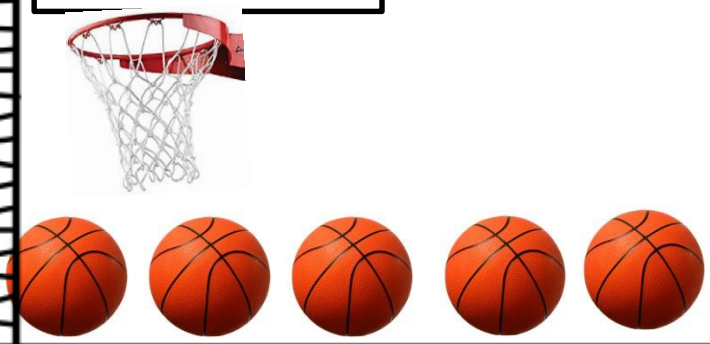

2-1=

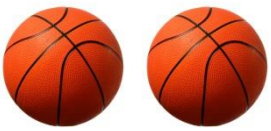

@elif_ogretmeenn

TOPLAMA İŞLEMLERİNİ YAPALIM.

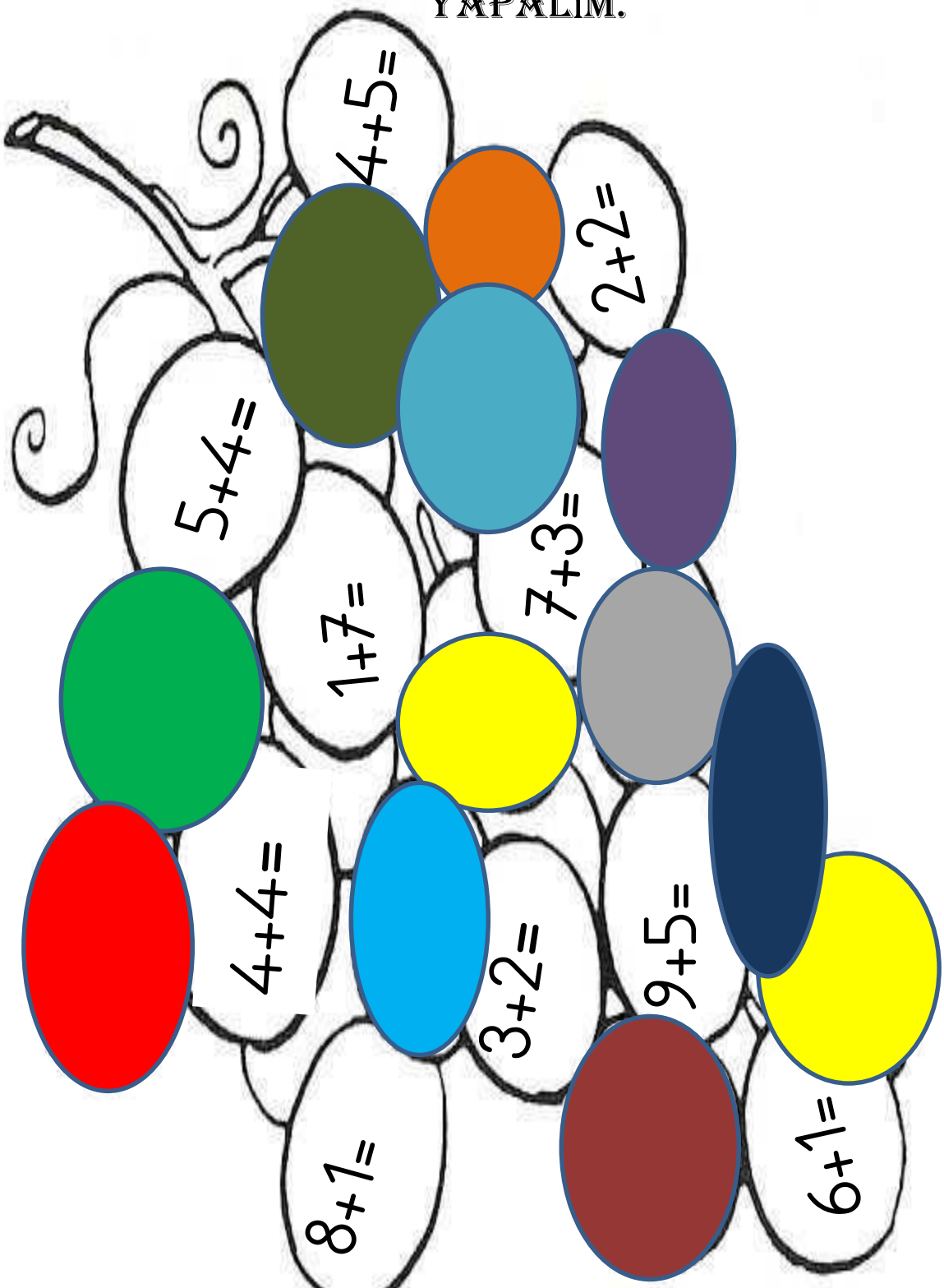

@elif_ogretmeenn

TAM-YARIM

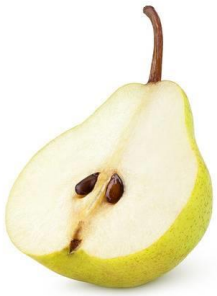
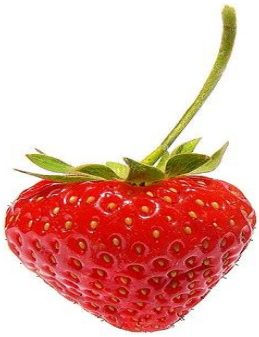
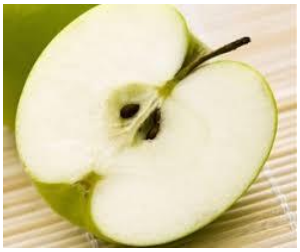
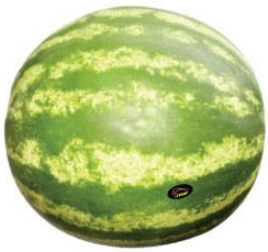
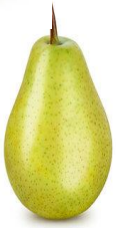
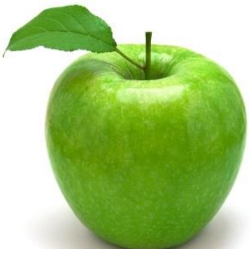
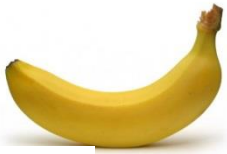
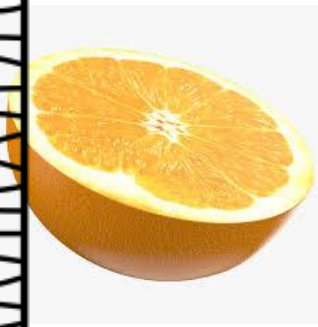
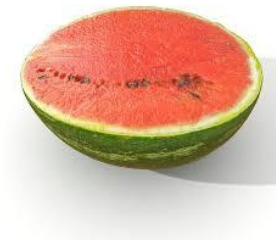
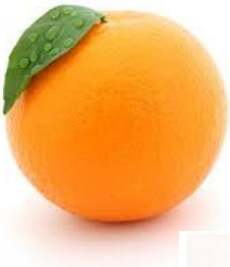
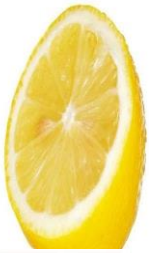
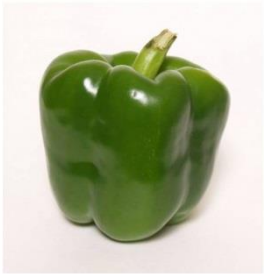
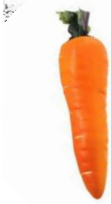
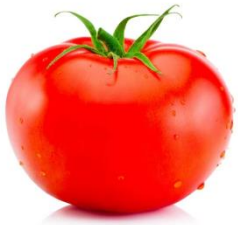
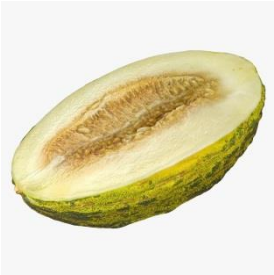

Yarım olanlar kaç tane

@elif_ogretmeenn

Tam olanlar kaç tane

Görselde eksik yerleri örüntüye göre tamamlayınız.

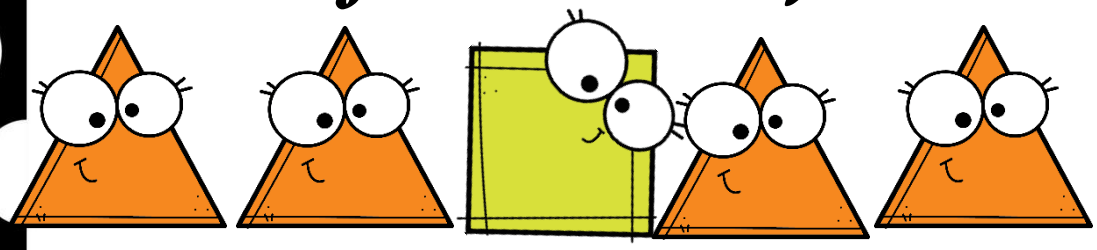

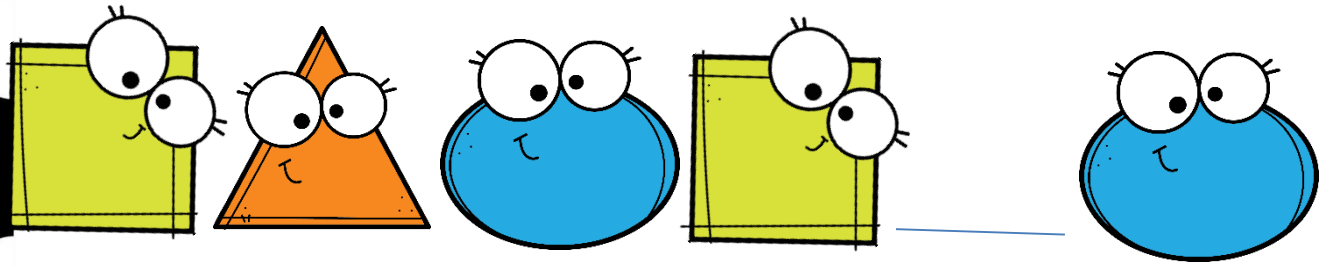

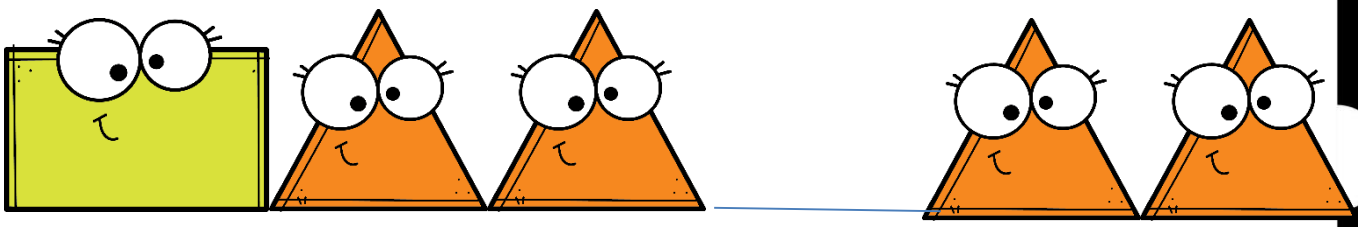

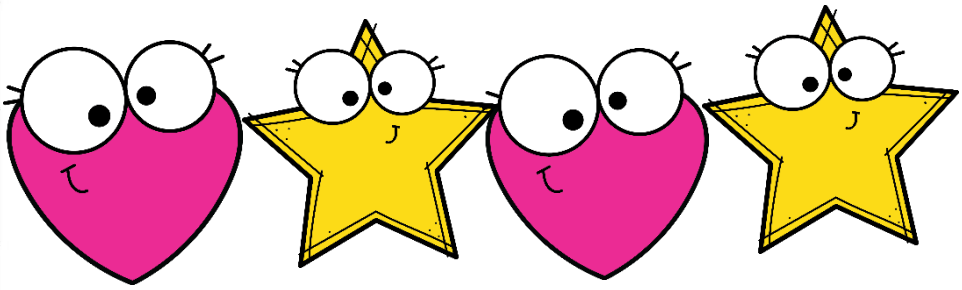

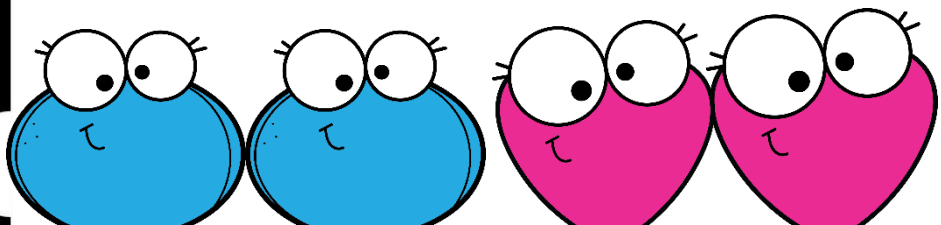

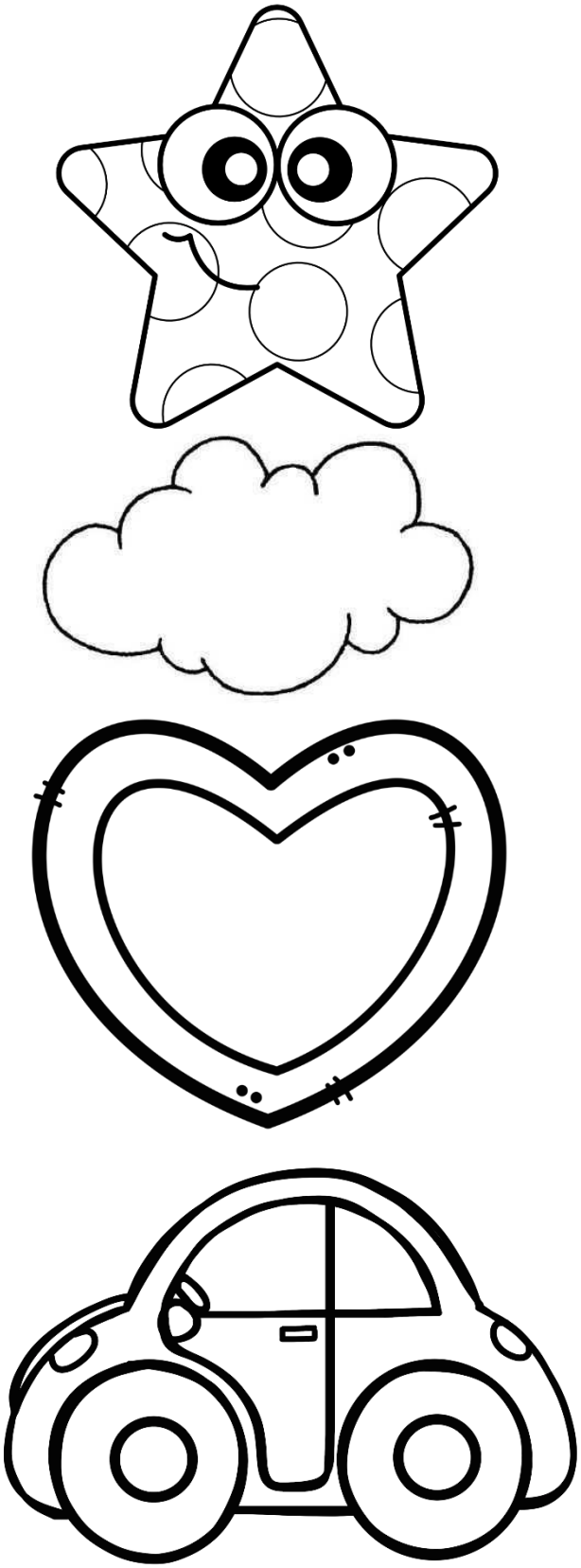

Aşağıdaki eşitliklerde boş bırakılan yerlere uygun sayıları yazalım görselleri renklendirelim

8+2= 5 +

15-3= 6 +

+5=12+3

16-8=4+

7+ =15-4

10+5=6+

6+6=18-

4x =8x1

3x5=5x