TAM SAATLERİ ÖĞRENİYORUM

Aşağıdaki saatlerin kaçı gösterdiğini yazınız.

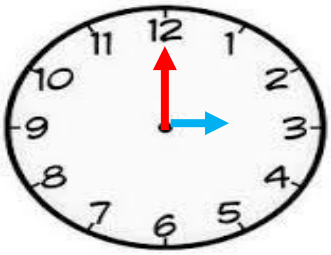
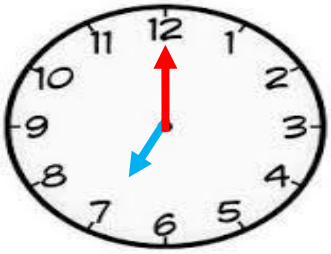
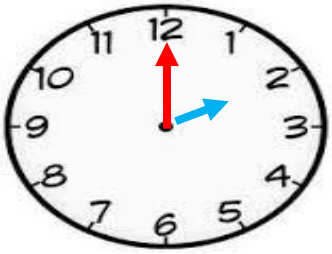
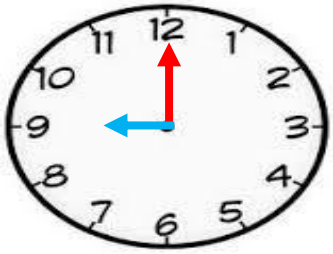

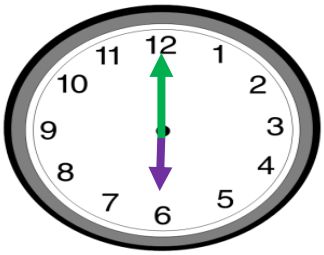
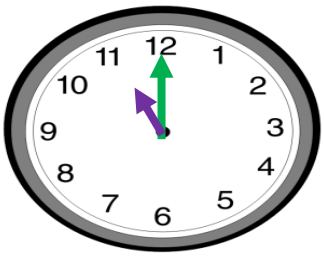
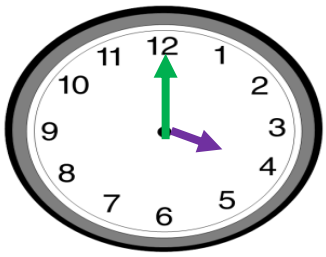
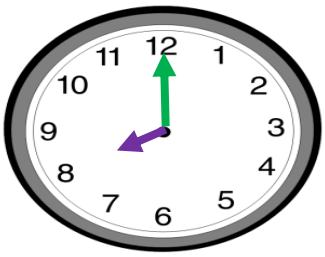

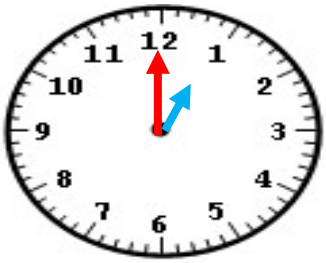
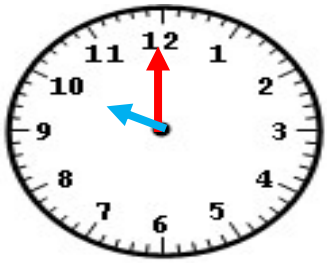
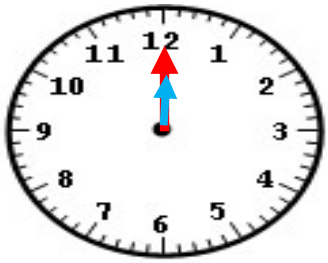
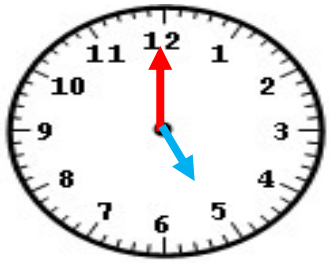

Verilen saatlere göre akrep ve yelkovan çiziniz.

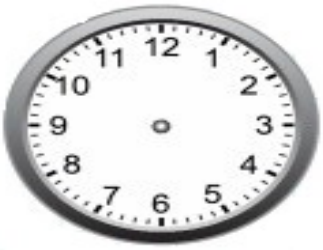

Saat: 3.00

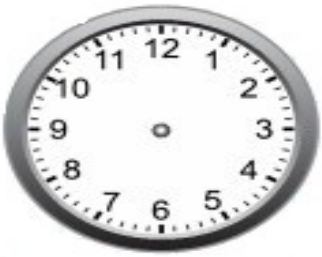

Saat: 1 0.00

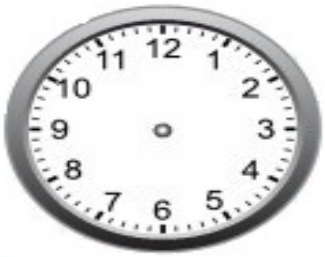

Saat: 9.00

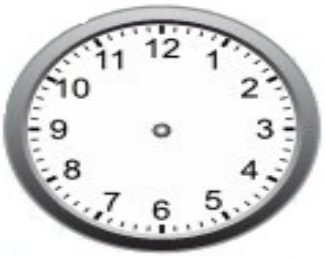

Saat: 6.00

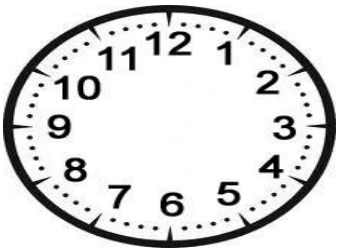

Saat 7.00

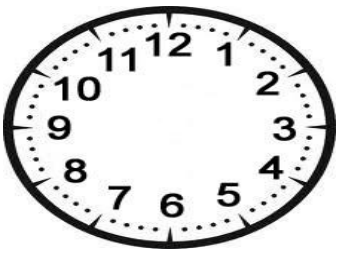

Saat 1 2.00

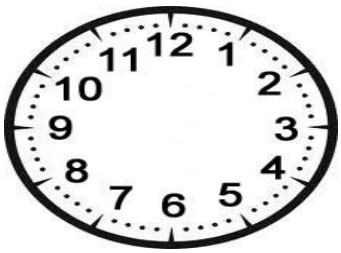

Saat 2.00

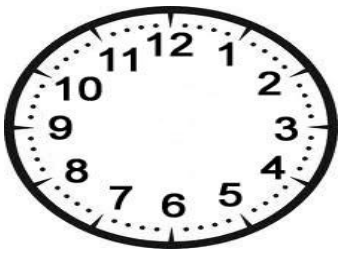

Saat 1 1 .00

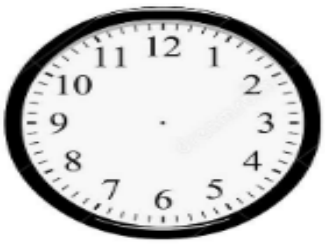

Saat 5.00

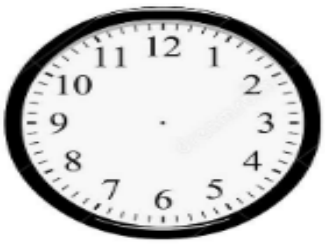

Saat 8.00

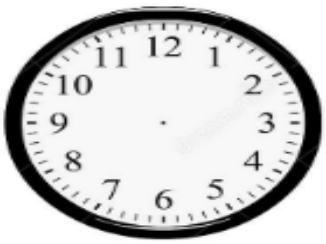

Saat 4.00

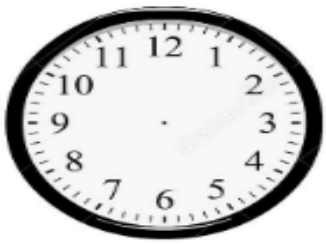

Saat 1 .00