3. Sınıf

FEN BİLİMLERİ

Adı ve Soyadı : .....
Sınıfı : ..... Numarası : .....

MADDENİN HALLERİ

Resimdeki maddelere katı olanlara "K" , sıvı olanlara "S" , gaz olanlara "G" yazalım .

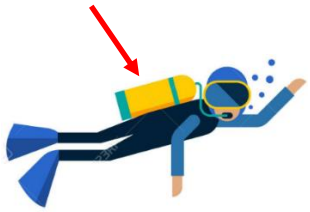

.....

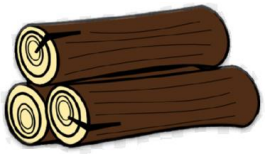

.....

süt

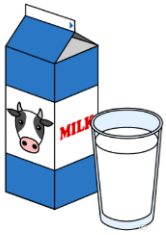

.....

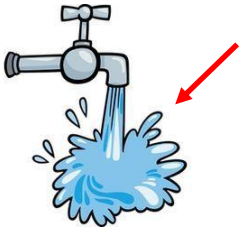

.....

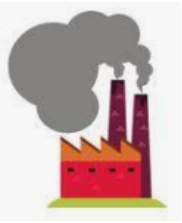

.....

tüp gaz

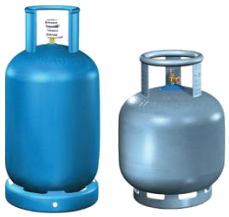

.....

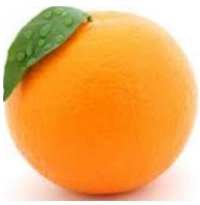

.....

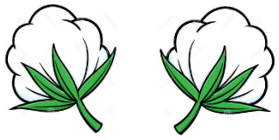

pamuk

.....

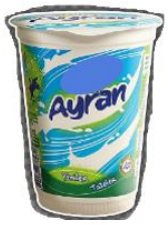

.....

sirke

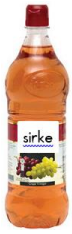

.....

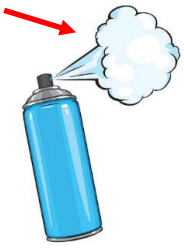

.....

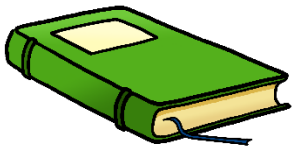

.....