ÇOKLUKLARIN NESNE SAYILARI 2

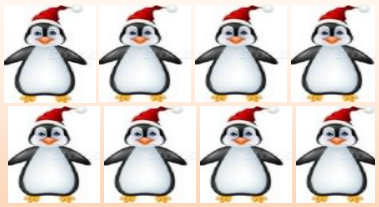

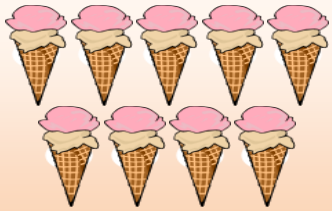

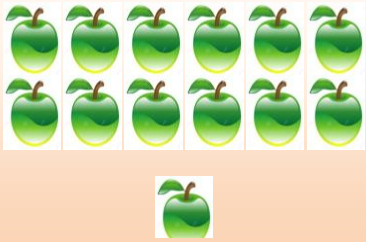

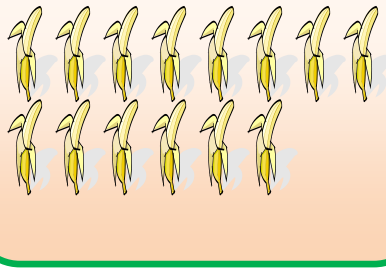

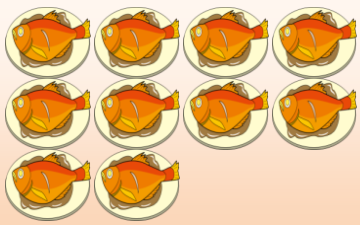

Aşağıda görseli verilen çokluklarla ifade edilen sayıları eşleştiriniz.

18

13

14

15

16

8

11

10

9

12

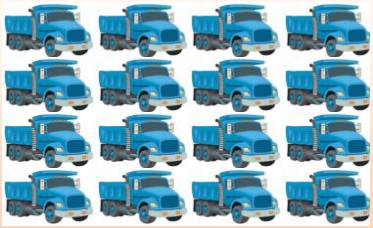

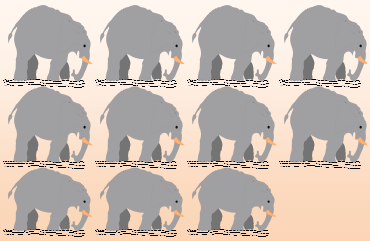

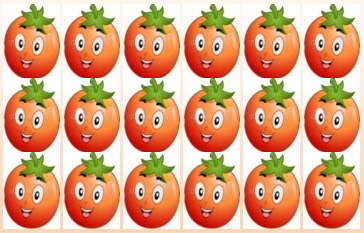

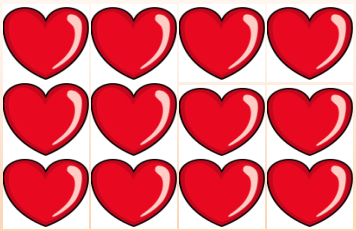

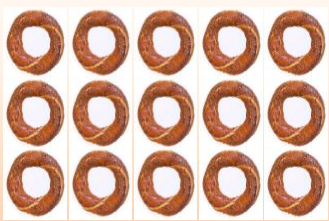