ONLUK VE BİRLİK

- Aşağıdaki nesneleri sayalım, on tanesini yuvarlak içine alalım. Kaç nesne olduğunu, kaç onluk ve birlikten oluştuğunu yazalım.

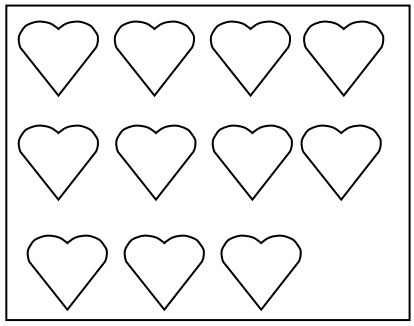

.....onluk .....birlik

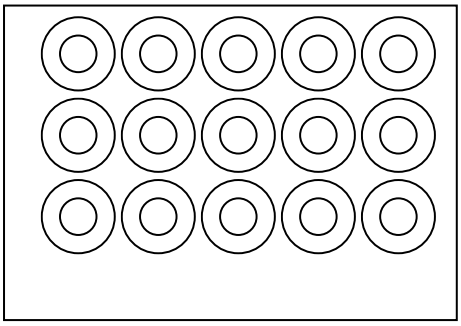

.....onluk .....birlik

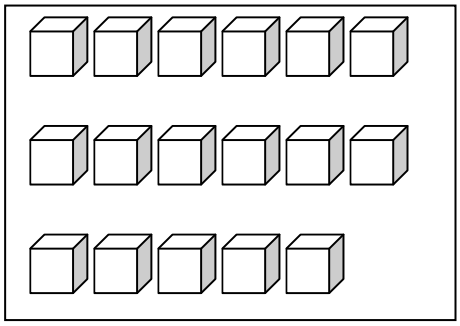

.....onluk .....birlik

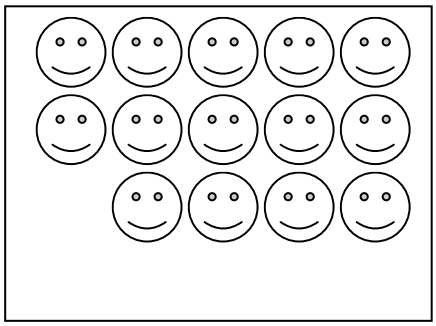

.....onluk .....birlik

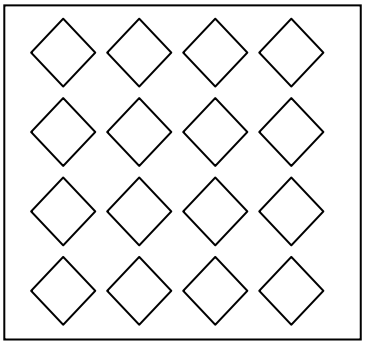

.....onluk .....birlik

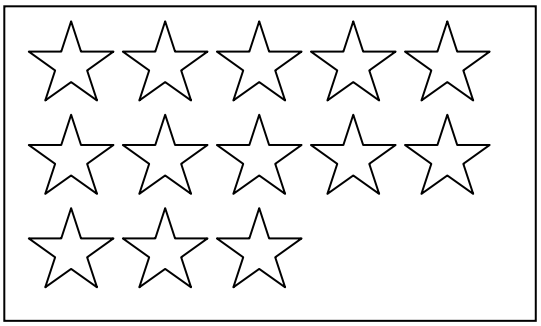

.....onluk .....birlik

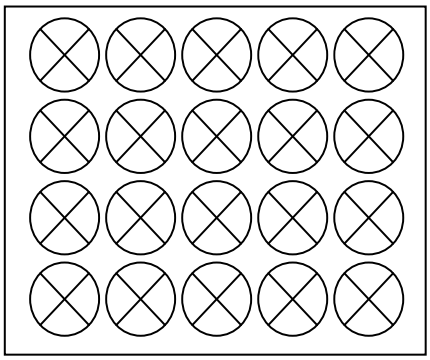

.....onluk .....birlik

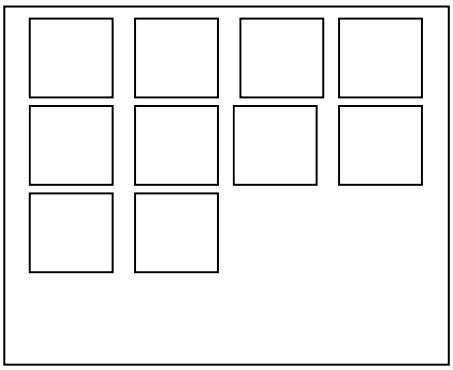

.....onluk .....birlik

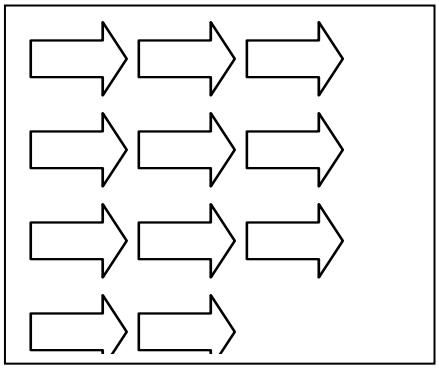

.....onluk .....birlik