ÇOKLUKLARIN NESNE SAYILARI 1

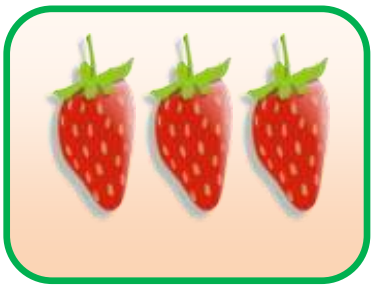

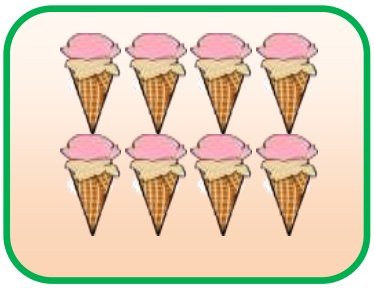

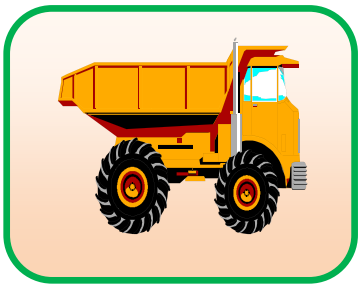

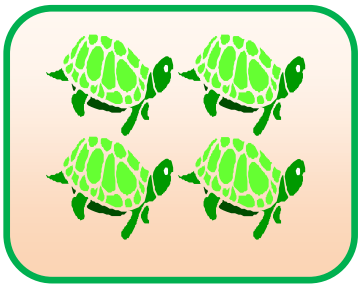

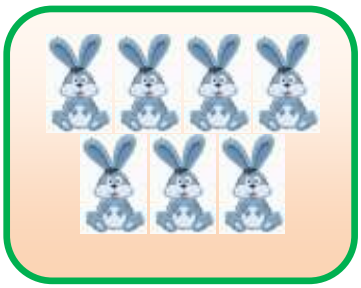

Aşağıda görseli verilen çokluklarla ifade edilen sayıları eşleştiriniz.

0

9

2

4

7

5

3

8

6

1

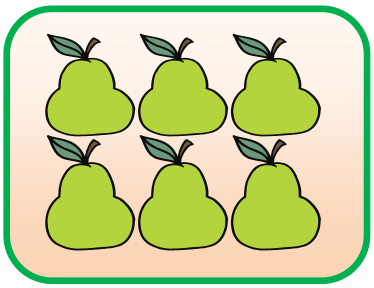

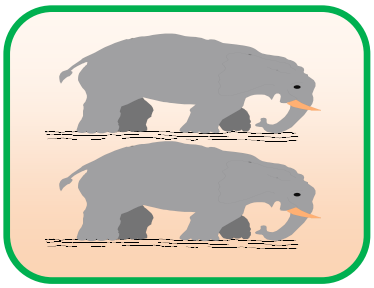

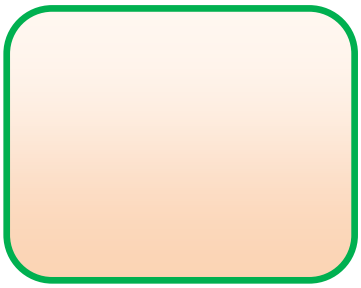

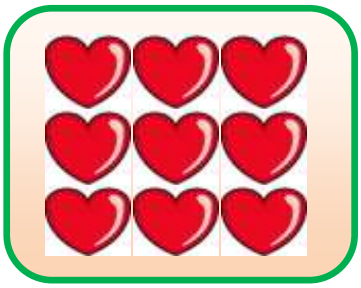

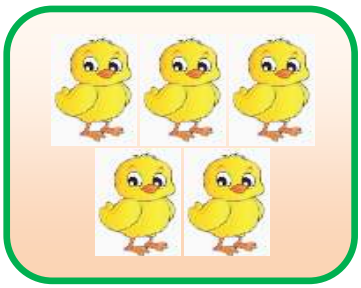

İskender07 (ilkokul etkinlikleri)