ONLUK BİRLİK

→ 10 tane birliğin meydana getirdiği topluluğa onluk denir.

→ Onluk oluşabilmesi için şartımız 10 tane birlik

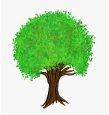

→ birlik

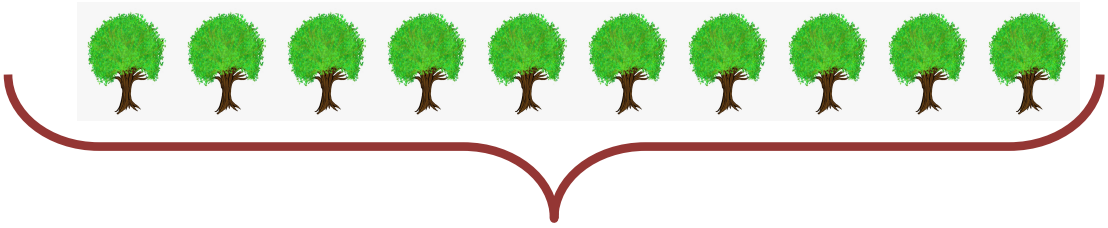

10 tane → 1 onluk

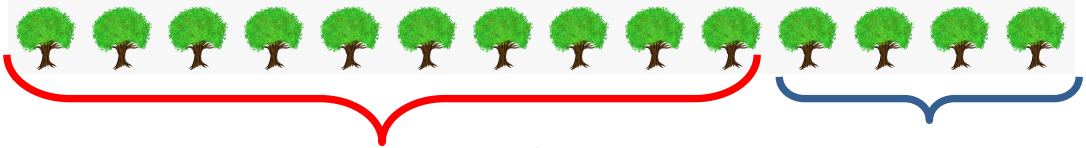

1 onluk = 10 4 birlik = 4

1 onluk 4 birlik → 14

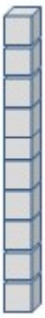

→ onluk

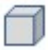

→ birlik

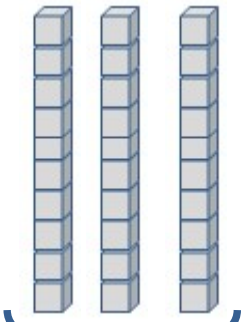

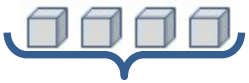

3 onluk

10 10 10

4 birlik

1 1 1 1

34

@selmaozcan5506

ONLUK BİRLİK

Aşağıdaki nesneleri sayalım, kaç nesne olduğunu, kaç onluk ve birlikten oluştuğunu yazalım.

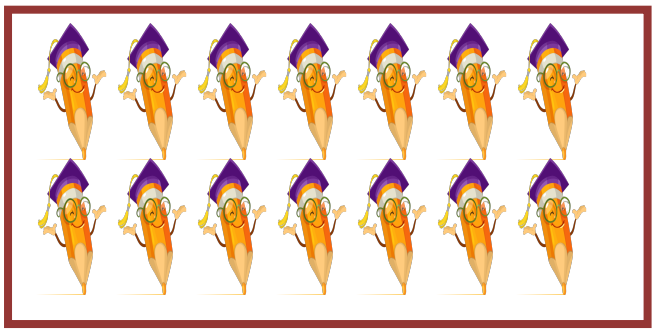

1 onluk + 4 birlik → 14

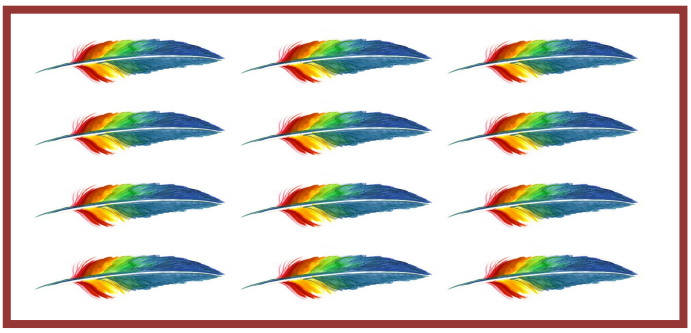

.....onluk + ...birlik → ....

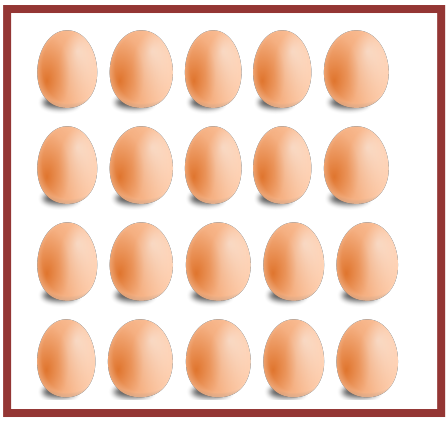

.....onluk + ...birlik → ....

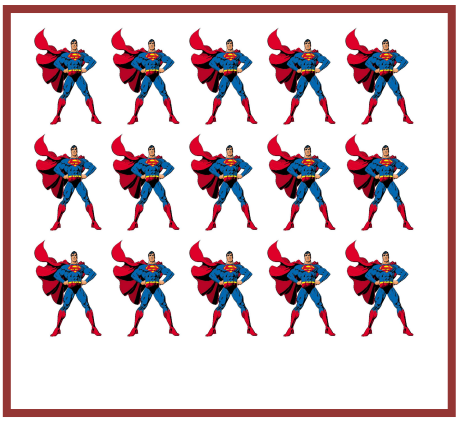

.....onluk + ...birlik → ....

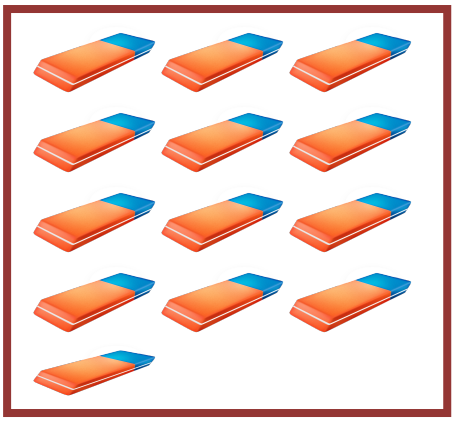

.....onluk + ...birlik → ....

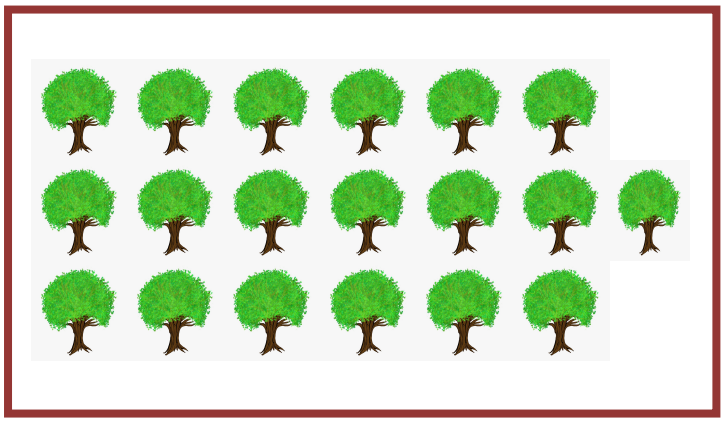

.....onluk + ...birlik → .....

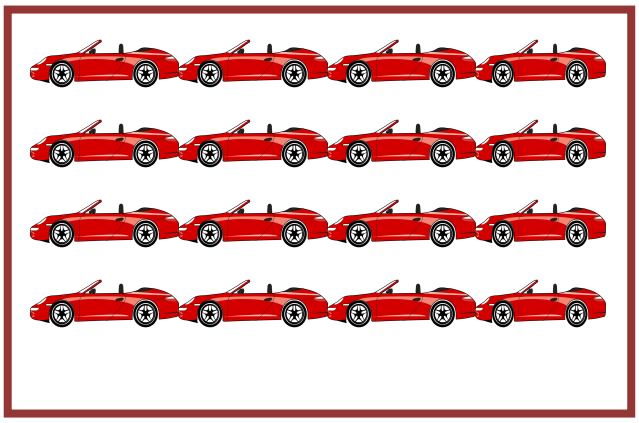

.....onluk + ...birlik → .....

@selmaozcan5506

ONLUK BİRLİK

0, 1, 2, 3, 4, 5, 6, 7, 8, 9 10 tane rakam vardır.

10, 11,12,....., 99 sayıları iki rakamla yazılan sayılardır.

35 = 3 onluk + 5 birlik	6 onluk +5 birlik = ...
26 =..... onluk + ... birlik	1 onluk + 9 birlik= .....
42= ..... onluk + ... Birlik	2 onluk + 4 birlik= .....
17 = ... onluk + ... Birlik	3 onluk + 2 birlik= .....
50 = ... onluk + ... birlik	5 onluk + 7 birlik= .....
63 = ... onluk + ... birlik	4 onluk + 8 birlik= .....
39 = ... onluk + ... birlik	7 onluk + 0 birlik= .....
71 = ... onluk + ... birlik	1 onluk + 0 birlik= .....
84 = ... onluk + ... birlik	2 onluk + 9 birlik= .....
18 = ... onluk + ... birlik	3 onluk + 6 birlik= .....
66 = ... onluk + ... birlik	8 onluk + 5 birlik= .....
32 = ... onluk + ... birlik	7 onluk + 2 birlik= .....
7 = ... onluk + ... birlik	1 onluk + 4 birlik= .....
63 = ... onluk + ... birlik	2 onluk + 6 birlik= .....
21 = ... onluk + ... birlik	3 onluk + 7 birlik= .....
19 = ... onluk + ... birlik	9 birlik + 5 birlik= .....
48 = ... onluk + ... birlik	8 birlik + 0 birlik= .....
55 = ... onluk + ... birlik	6 onluk + 6 birlik= .....

@selmaozcan5506

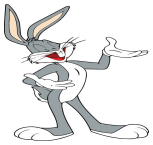

Aşağıdaki onluk ve birlik blokların hangi sayıları oluşturduklarını altlarına yazın.

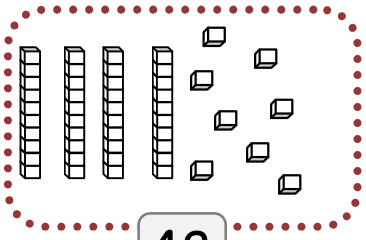

48.

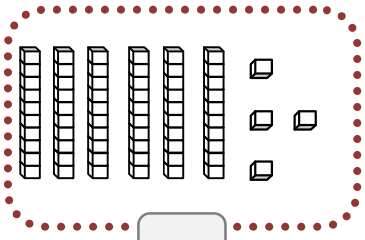

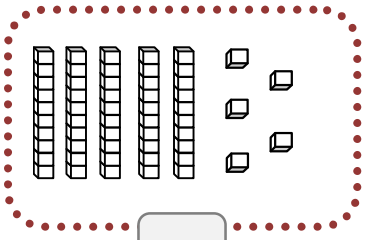

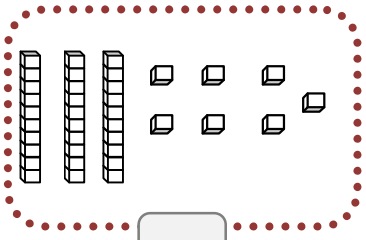

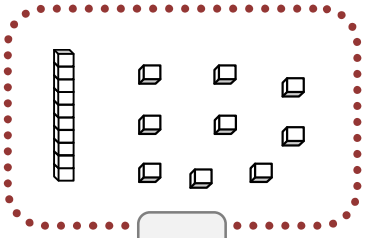

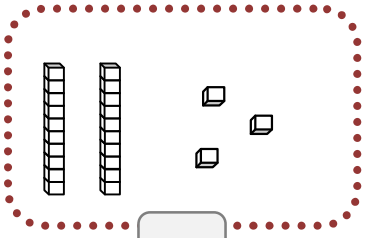

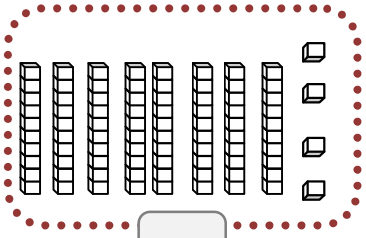

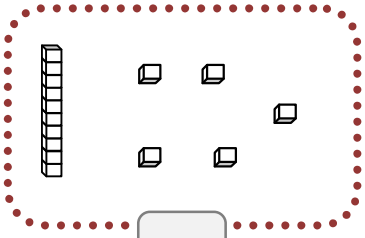

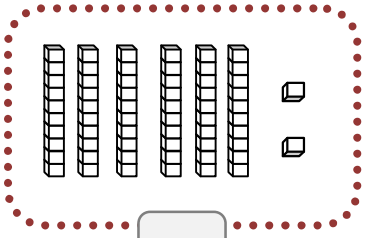

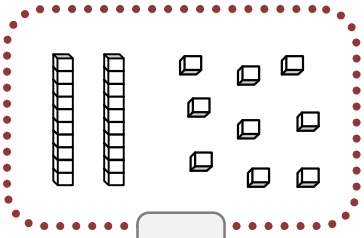

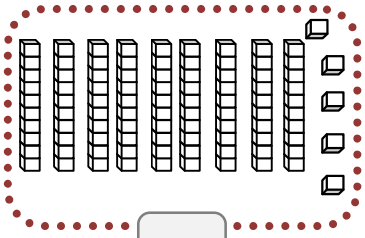

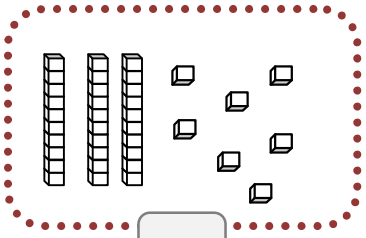

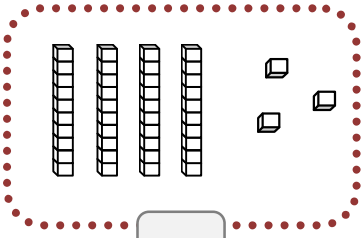

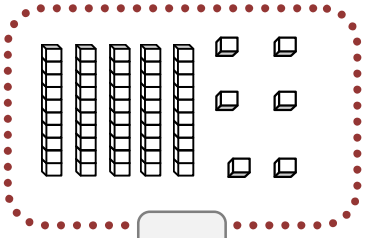

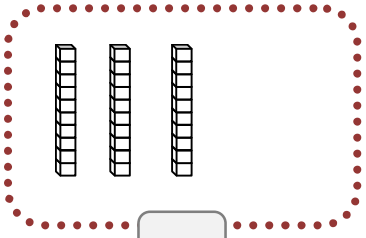

@selmaozcan5506

ONLUK BİRLİK KAVRAMI

Aşağıdaki kutucukların içindeki varlıkları sayınız, onluk birliklerini yazınız.

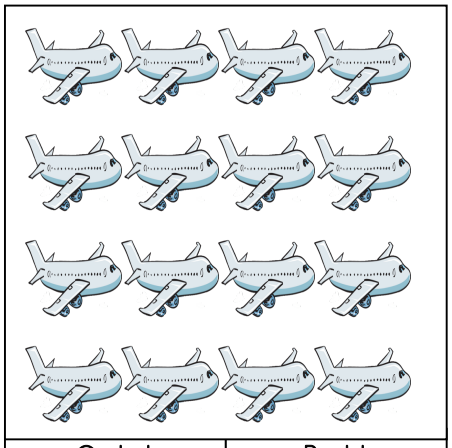

Onluk	Birlik
...	...
...	

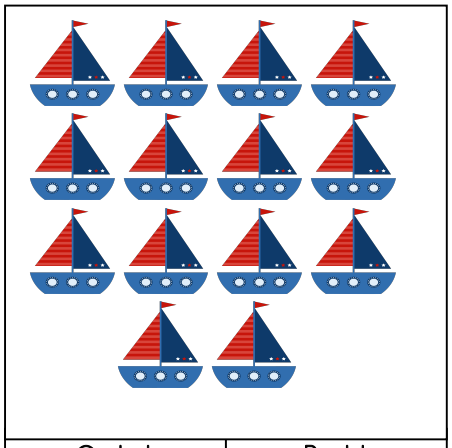

Onluk	Birlik
...	...
...	

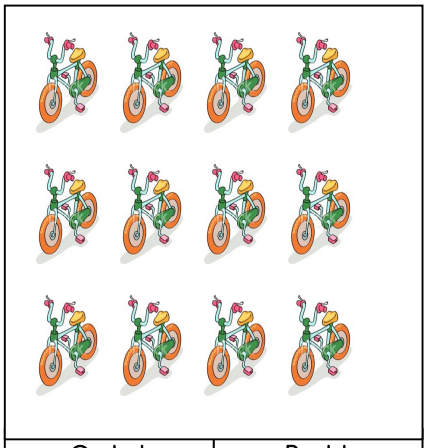

Onluk	Birlik
...	...
...	

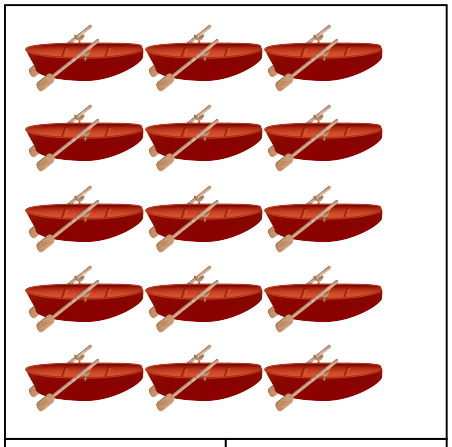

Onluk	Birlik
...	...
...	

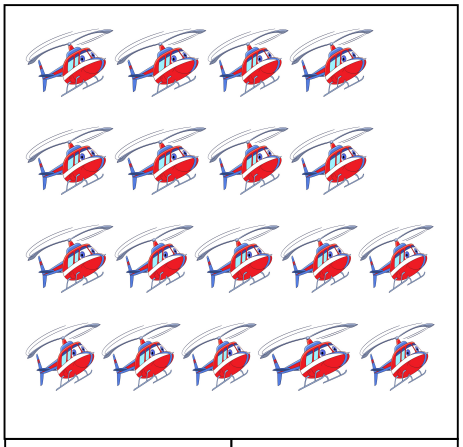

Onluk	Birlik
...	...
...	

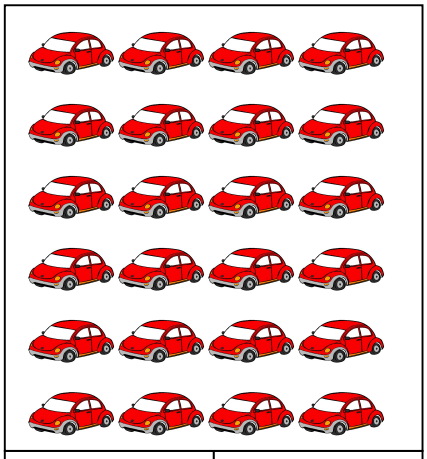

Onluk	Birlik
...	...
...	

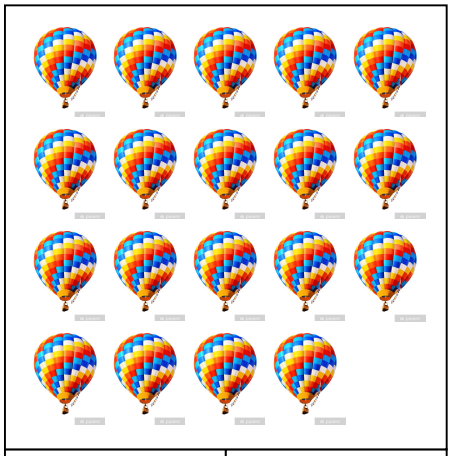

Onluk	Birlik
...	...
...	

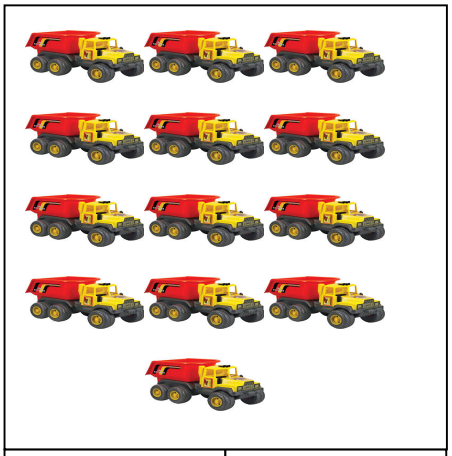

Onluk	Birlik
...	...
...	

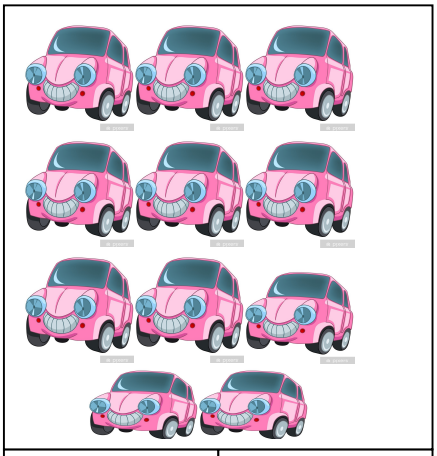

Onluk	Birlik
...	...
...	

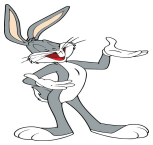

Çocuklar, aşağıda onluk ve birlikleri belirtilen sayıları yazalım.

4 onluk	3 birlik	1 onluk	7 birlik	3 onluk	9 birlik	8 onluk	5 birlik
40	3						
kırk	üç						
43							

2 onluk	4 birlik	5 onluk	1 birlik	6 onluk	0 birlik	4 onluk	6 birlik

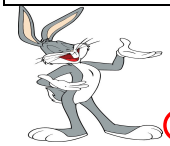

Çocuklar, aşağıda onluk ve birlikleri belirtilen sayıları yazalım.

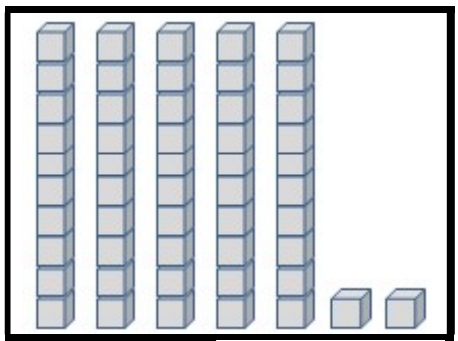

5 onluk	2 birlik
52	

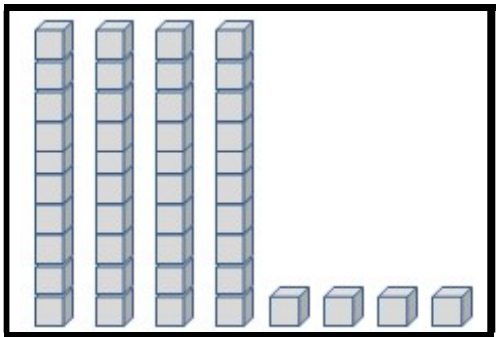

.....onluk	.....birlik
.....	

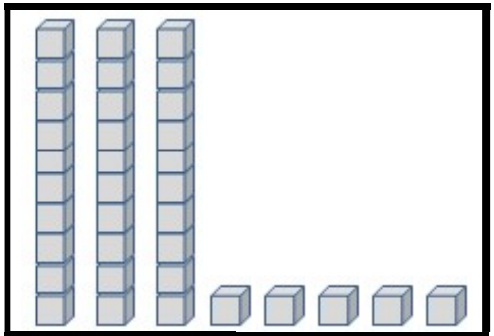

.....onluk	.....birlik
.....	

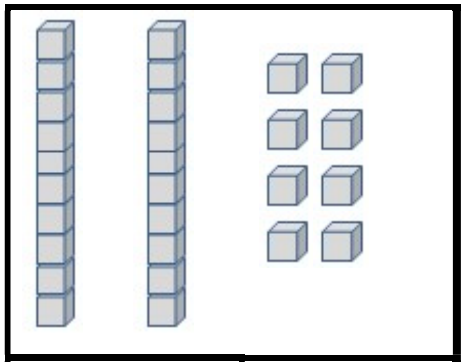

.....onluk	.....birlik
.....	

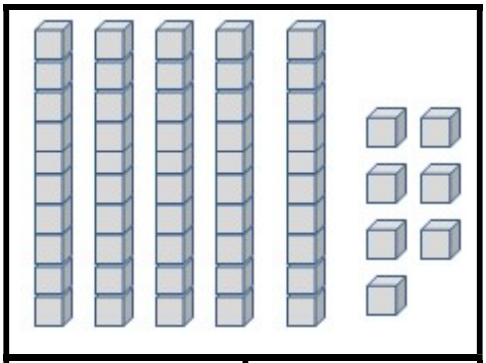

..... onluk	..... birlik
.....	

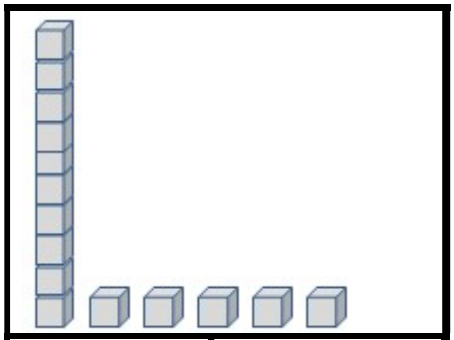

.... onluk	..... birlik
.....	

@selmaozcan5506

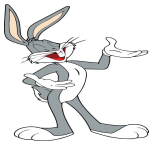

Çocuklar, aşağıda onluk ve birlikleri belirtilen sayıları yazalım.

	onluklar	birlikler
	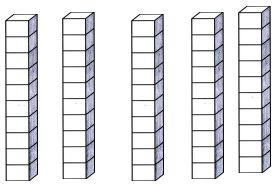	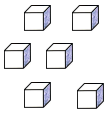
Sayı	.....	
Sayının okunuşu	....	.....

	onluklar	birlikler
	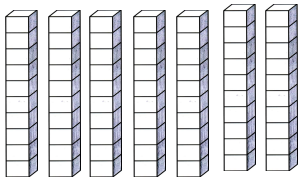	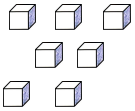
Sayı	.....	
Sayının okunuşu	.....	.....

	onluklar	birlikler
	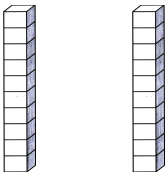	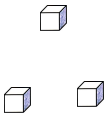
Sayı	.....	
Sayının okunuşu	....	.....

	onluklar	birlikler
	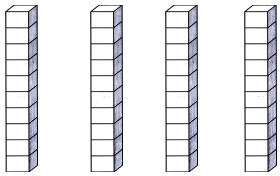	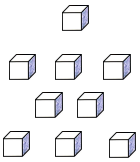
Sayı	.....	
Sayının okunuşu	.....	.....

	onluklar	birlikler
	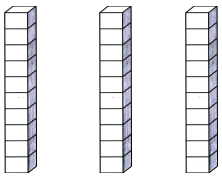	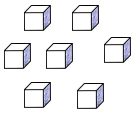
Sayı	.....	
Sayının okunuşu	....	.....

	onluklar	birlikler
	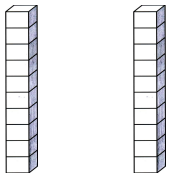	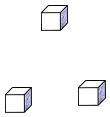
Sayı	.....	
Sayının okunuşu	.....	.....

	onluklar	birlikler
	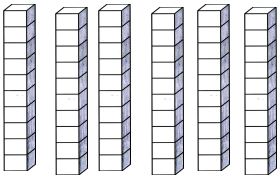	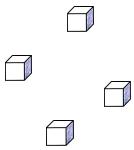
Sayı	.....	
Sayının okunuşu	....	.....

	onluklar	birlikler
	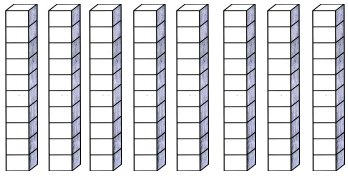	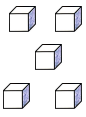
Sayı	.....	
Sayının okunuşu	.....	.....

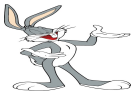

Abaküste gösterilen sayıları rakamla yazınız.

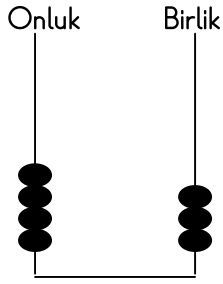

43

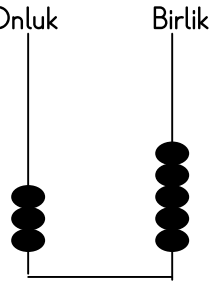

……..

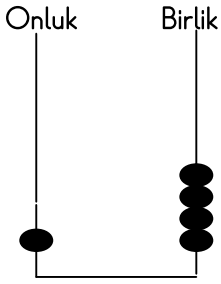

……..

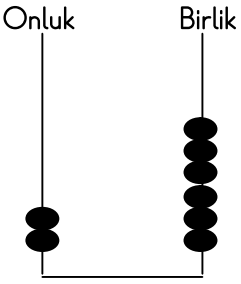

……

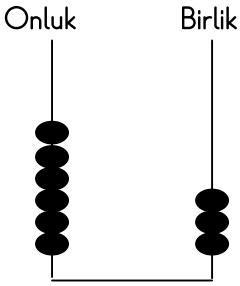

……

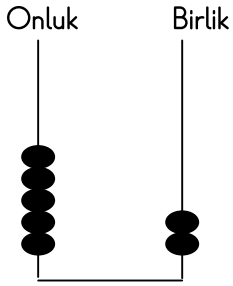

……..

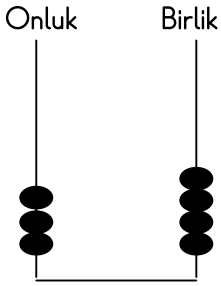

……..

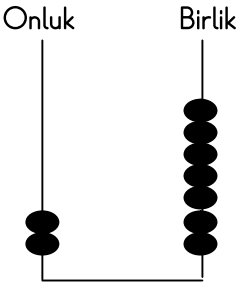

……

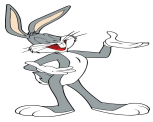

Verilen doğal sayıları abaküste gösteriniz.

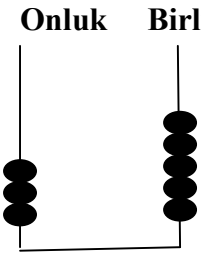

35

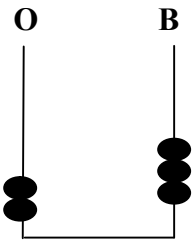

23

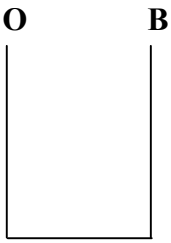

37

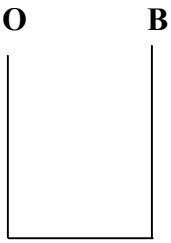

53

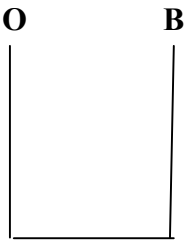

65

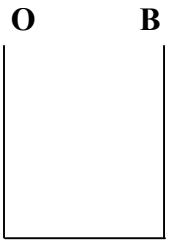

72

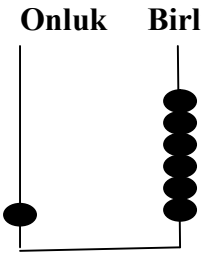

…16

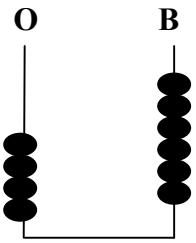

42

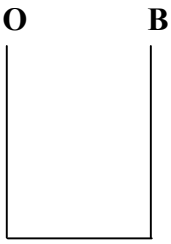

29

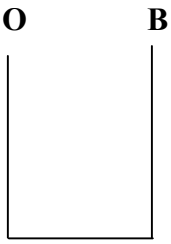

18

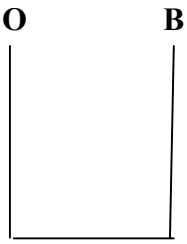

32

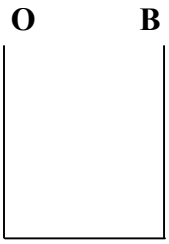

80

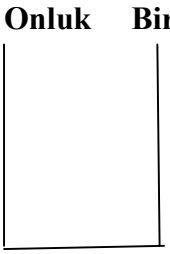

14

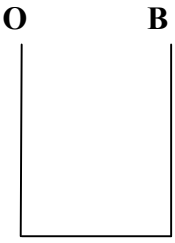

22

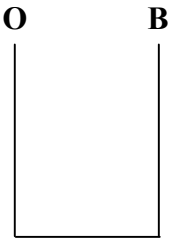

34

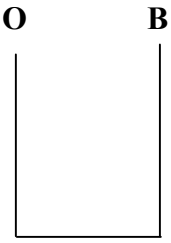

47

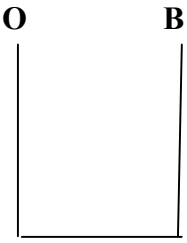

61

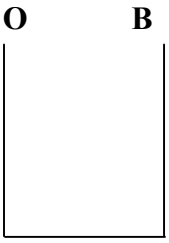

26

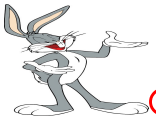

Onluk ve birlikleri verilen sayıları okuyalım. Şekilleri örnekteki gibi sayı kadar boyayalım.

14 → 1 onluk 4 birlik

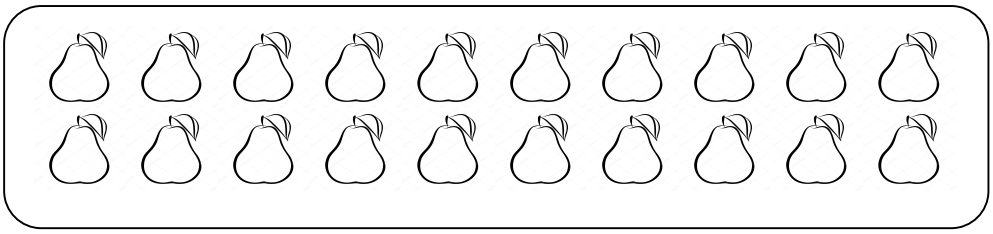

18 → 1 onluk 8 birlik

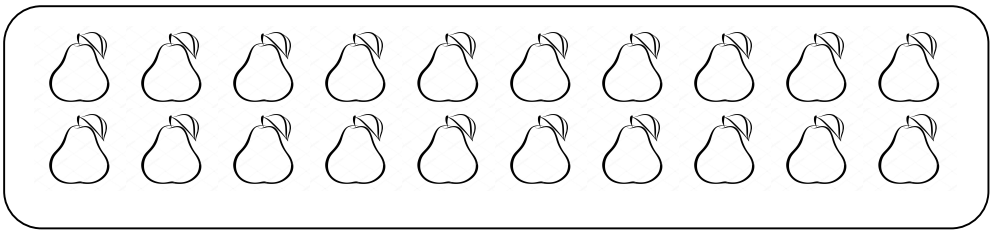

15 → 1 onluk 5 birlik

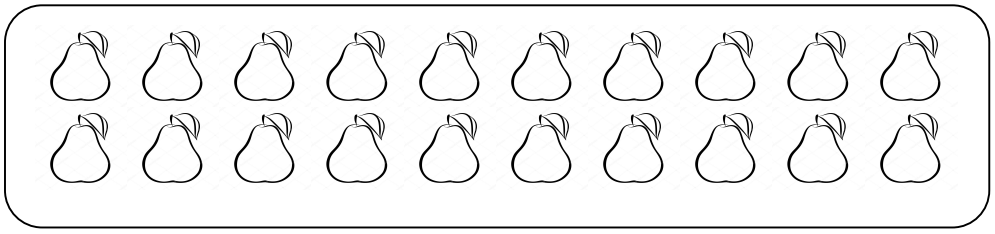

12 → 1 onluk 2 birlik

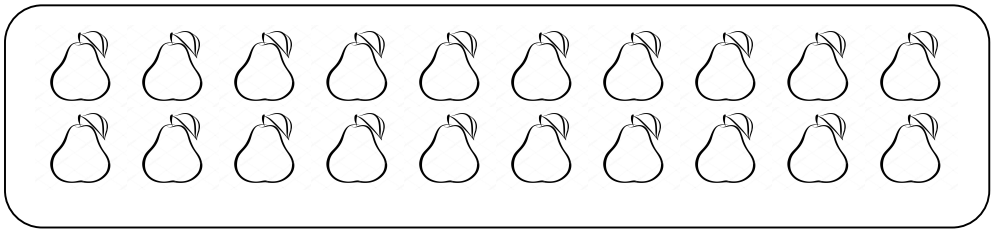

17 → 1 onluk 7 birlik

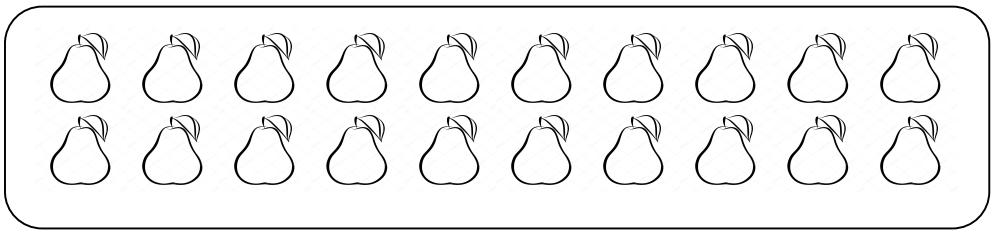

13 → 1 onluk 3 birlik

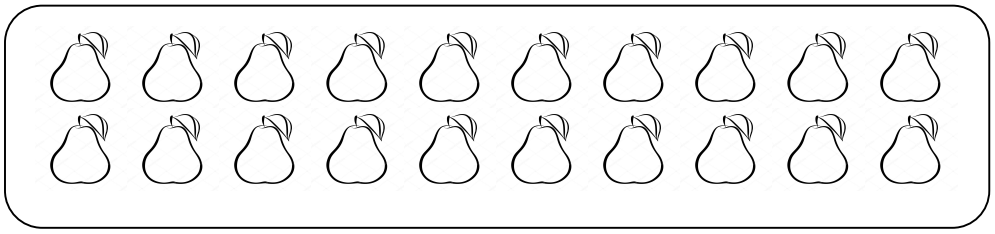

10 → 1 onluk

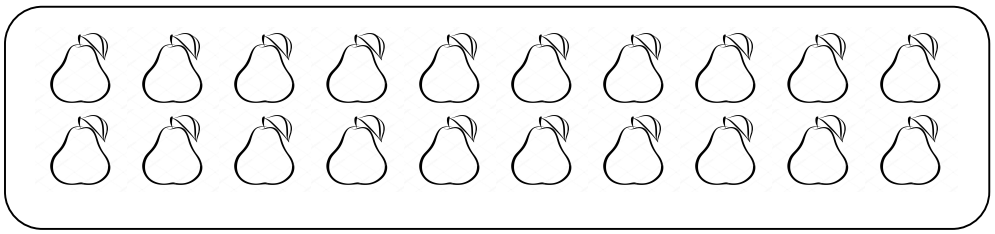

Verilen bilyeleri sayınız. Onluk ve birlik olarak gruplandırınız ve Boşlukları yazınız .

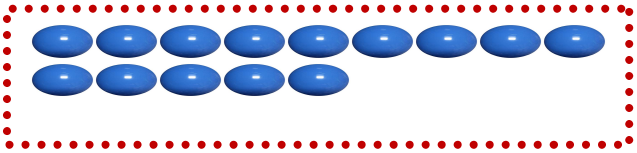

....1..onluk .....4....birlik

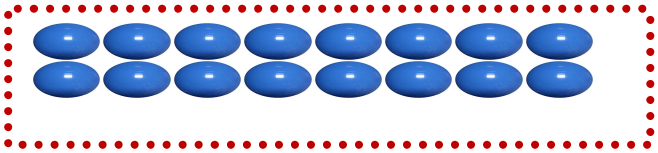

.....onluk .....birlik

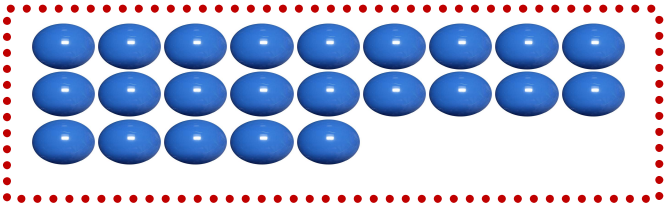

.....onluk .....birlik

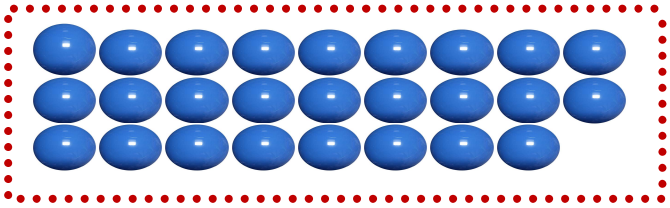

.....onluk .....birlik

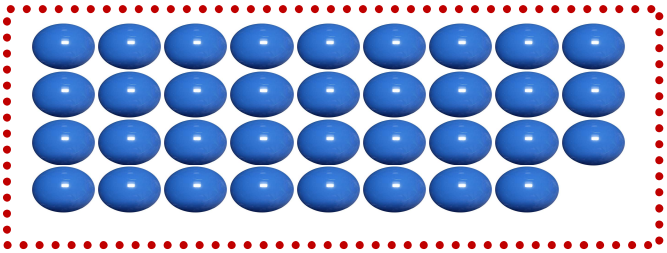

.....onluk .....birlik

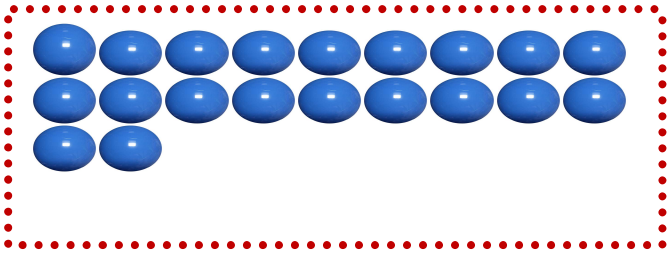

.....onluk .....birlik

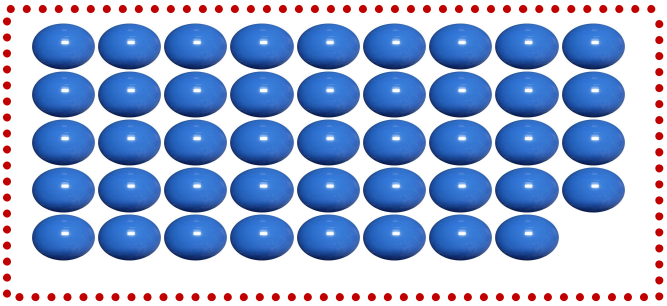

.....onluk .....birlik

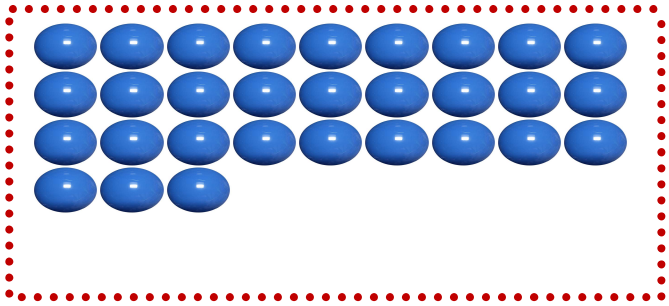

.....onluk .....birlik

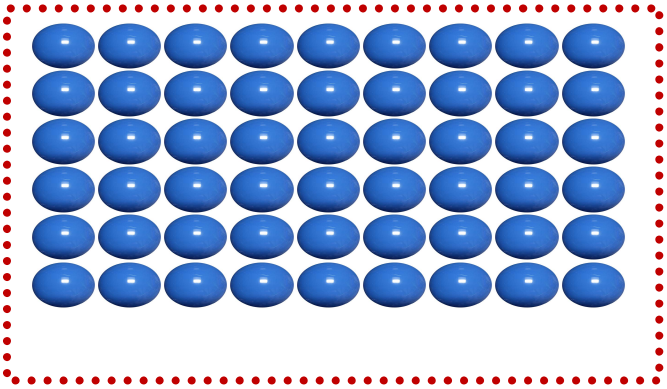

.....onluk .....birlik

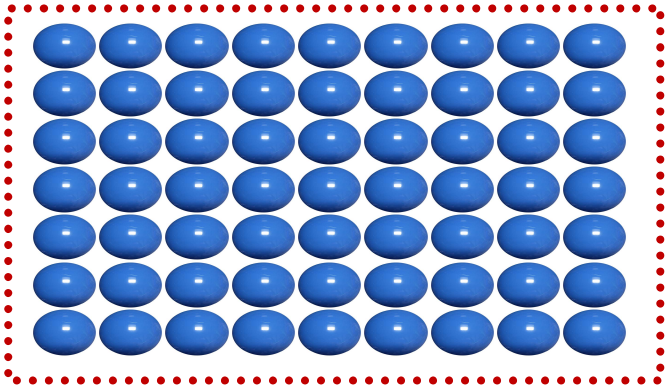

.....onluk .....birlik

@selmaozcan5506

Onluk Birlik Konu Değerlendirme Testi

1. 1 onluk ve 8 birlikten oluşan sayı aşağıdakilerden hangisidir?

A. 81 B. 18 C. 9

2.

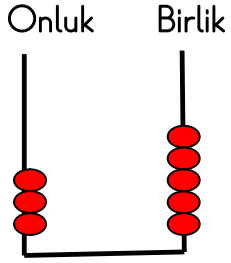

Aşağıdaki abaküste belirtilen sayı hangisidir? İşaretleyiniz.

A. 35 B. 43 C. 25

3.

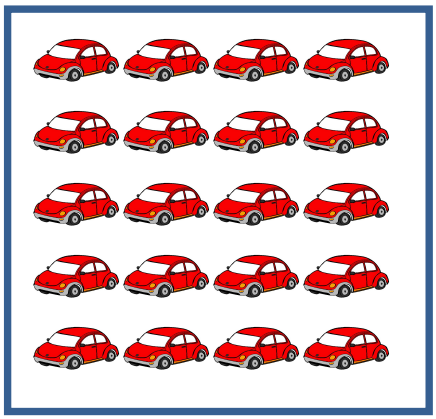

Yanda verilen arabaları sayalım. Arabaların sayısını bulalım. Arabaların sayısını gösteren onluk ve birlik tablosunu işaretleyelim.

A .

onluk	birlik
2	2

B.

onluk	birlik
1	2

C.

onluk	birlik
2	0

4. 56 sayısının kaç tane onluğu vardır? İşaretleyiniz.

A. 6 B. 9 C. 5

5. '3 onluk ve 2 birlik' ten oluşan sayının okunuşu aşağıdakilerden hangisidir?

A. yirmi üç B. üç iki C. otuz iki

6. Aşağıdakilerden hangisi '1 onluk ve 4 birlik' ten oluşan sayıyı gösterir?

A.

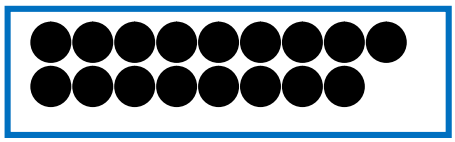

B.

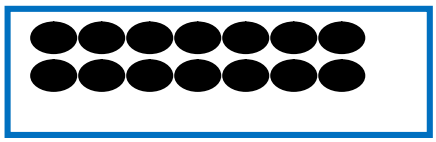

C.

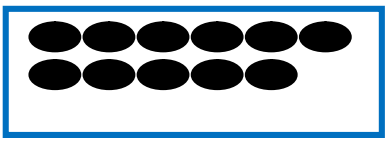

7. 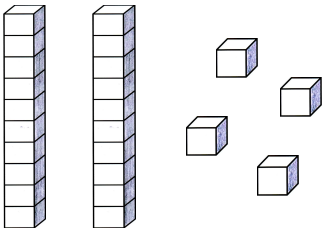

Yan taraftaki bloklarla oluşturulan sayı için aşağıdakilerden hangisi söylenemez?

A. 2 onluk ve 4 birlikten oluşmuştur.
B. Okunuşu 'yirmi üç' tür.
C. 2 birlik ve 4 onluktan oluşmuştur.

8. Aşağıda verilen abaküslerden hangisi 26 sayısını göstermektedir?

A. 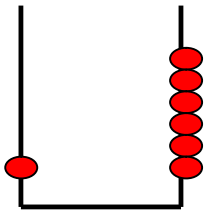

B. 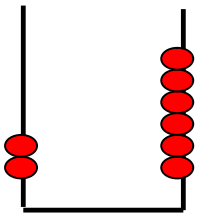

C. 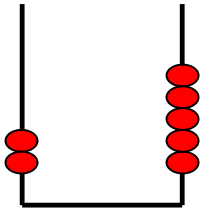

9. Aşağıda verilen taşıtları sayın ve onluk birlik şeklinde altlarına yazınız.

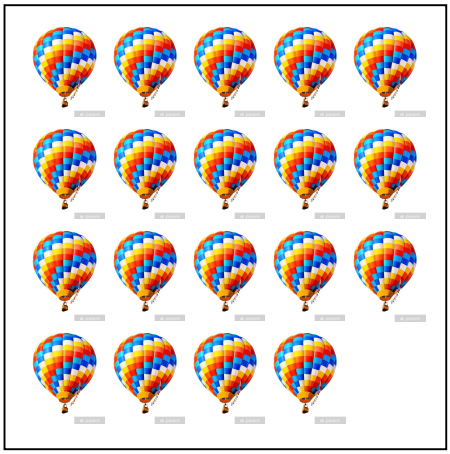

....onluk.....birlik

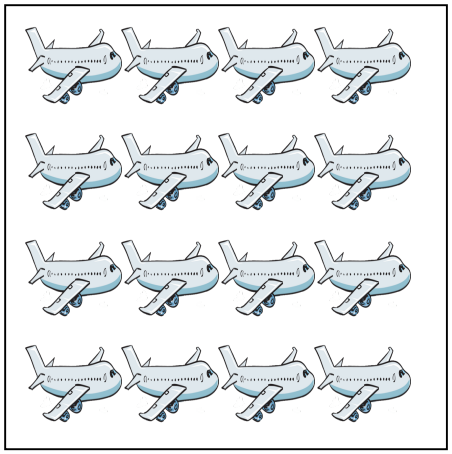

....onluk.....birlik

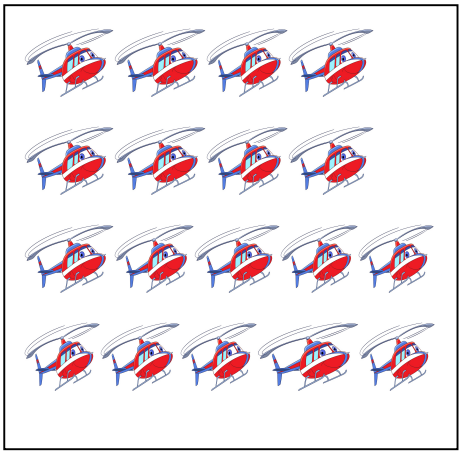

....onluk.....birlik

10. Aşağıdaki soruların cevaplarını karşılarına yazalım.

Onluk ve birliği aynı olan sayı yazar mısın?.....

7 birlik 3 onluk kaç eder? .....

28 sayısında kaç onluk vardır?.....

17 sayısına kaç eklersem 2 onluk eder?.....

8 rakamına kaç eklersem 1 onluk eder?.....

@selmaozcan5506