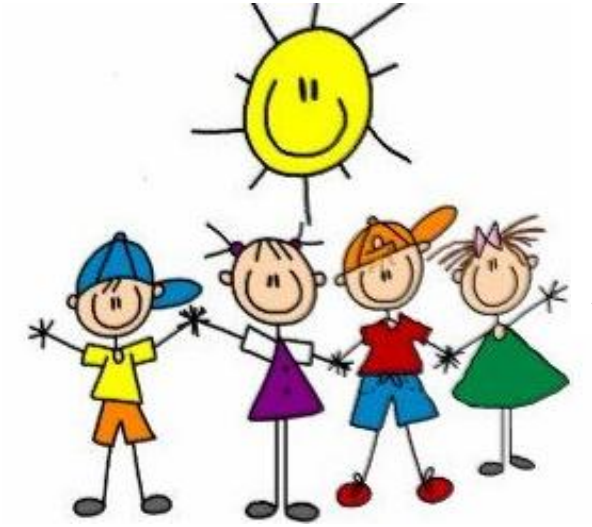

YARIM VE ÇEYREK SAATLER

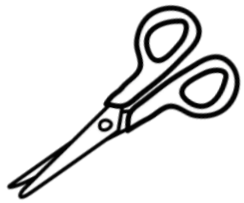

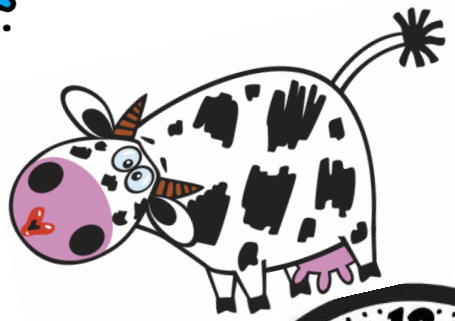

Aşağıdaki saat okunuşlarını kesin. Görselleri verilen saatlerin üzerine kestiğiniz okunuşları koyun. 5 Farklı sayfada, 5 farklı oyun alanı vardır. Karşılıklı 2 kişi de oynayabilir.

03.45

01.30	03.45	01.15	03.00

04.15	05.45	07.45	11.30

09:00	04.30	06.30	09.15

SAAT KAÇ ?

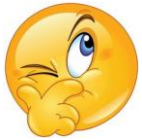

1

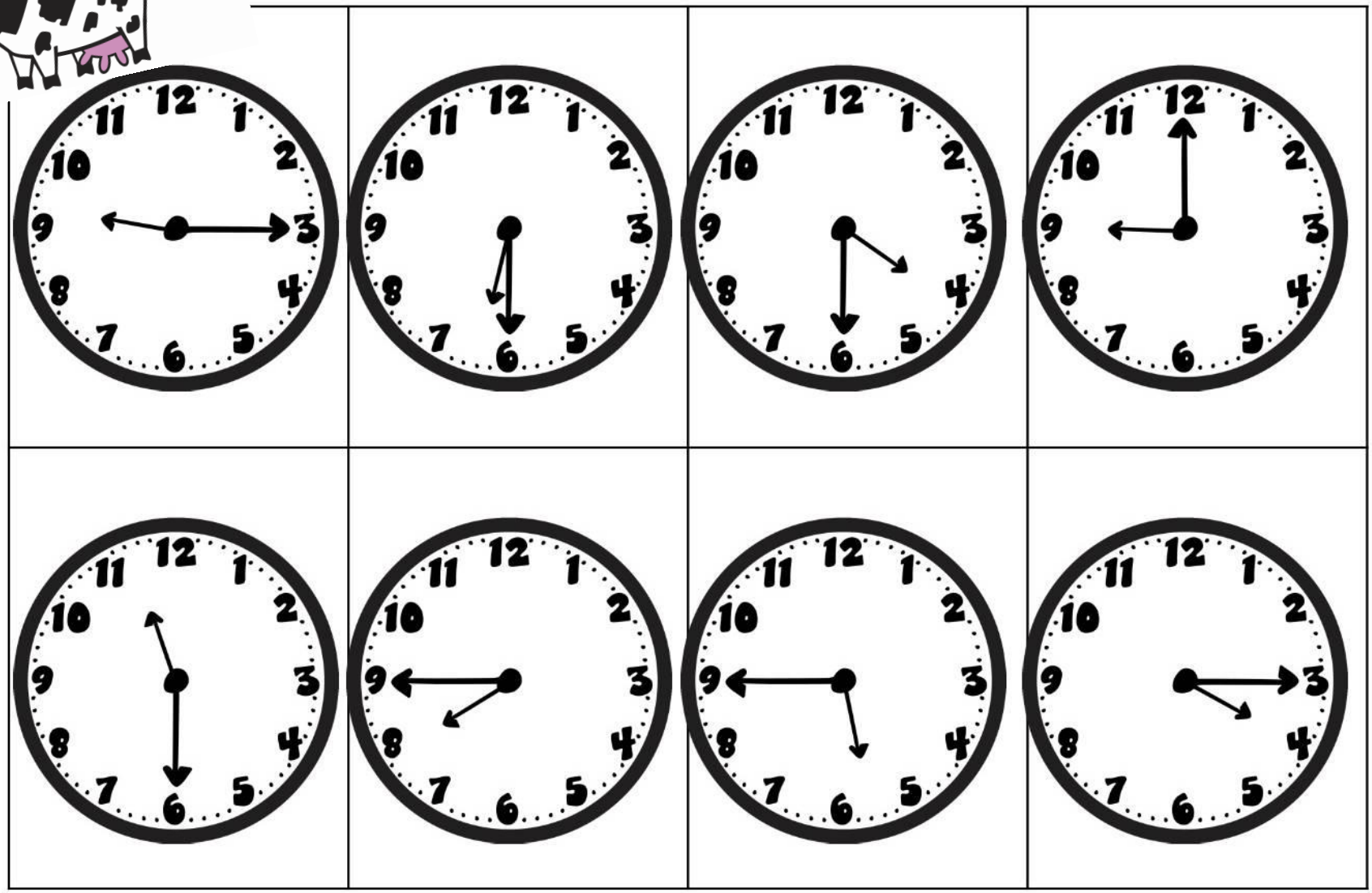

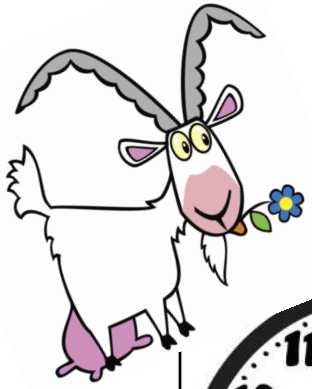

SAAT KAÇ ? 2

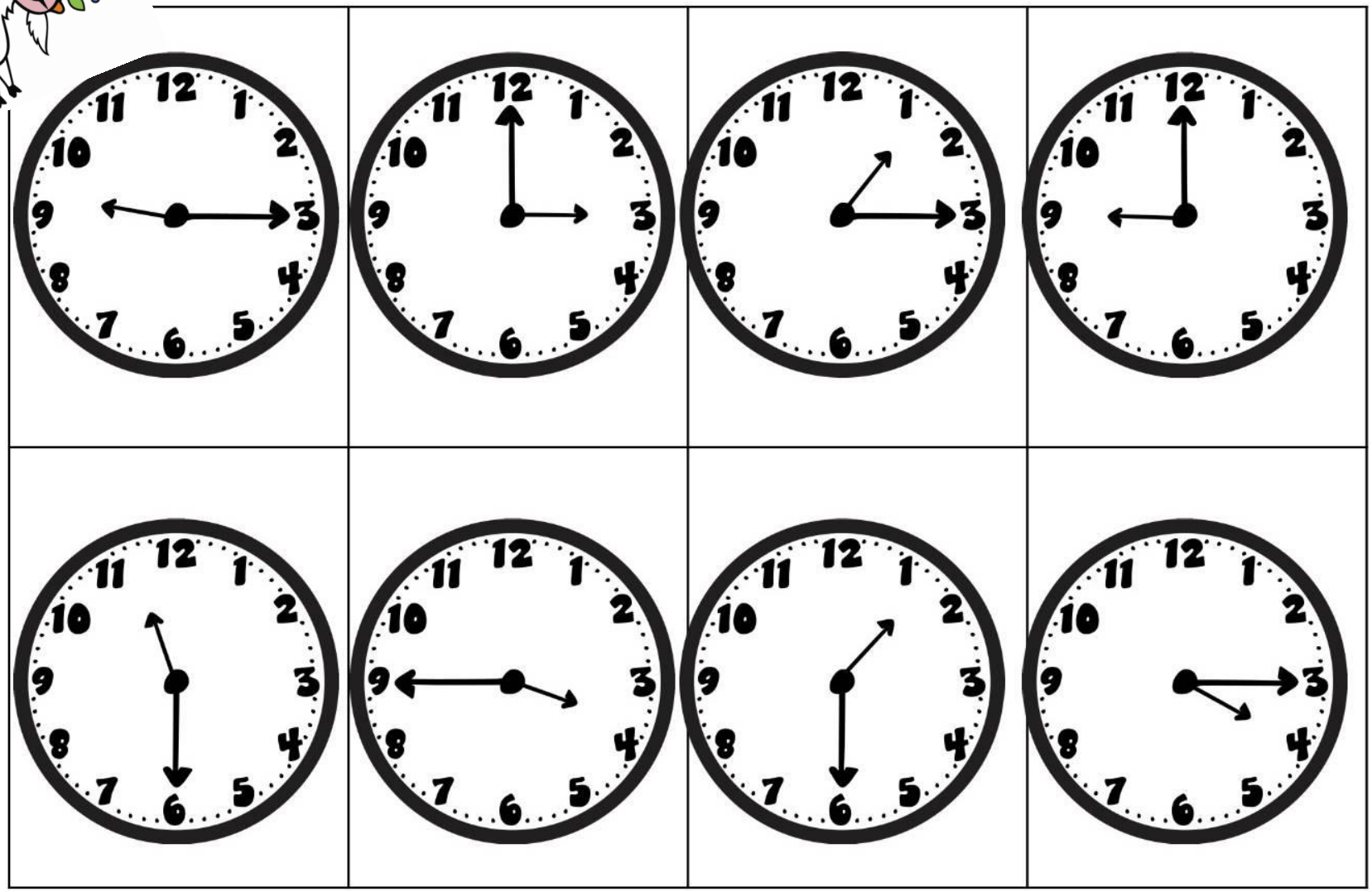

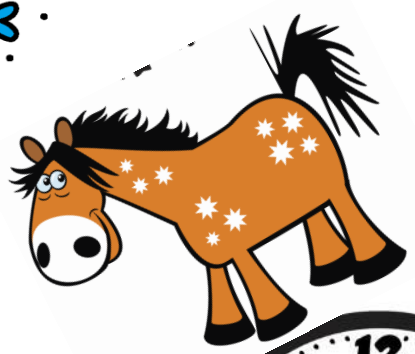

SAAT KAÇ ?

3

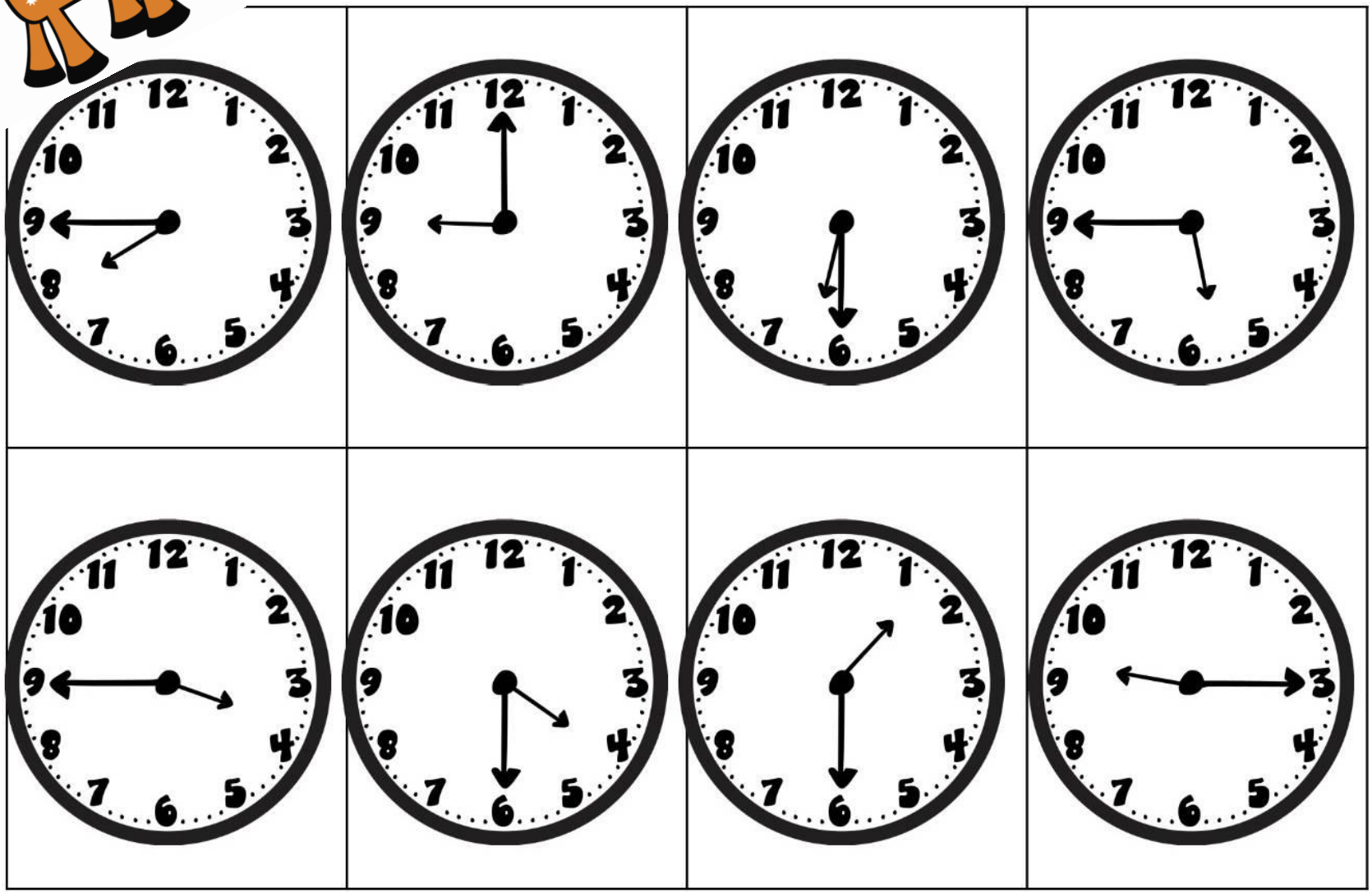

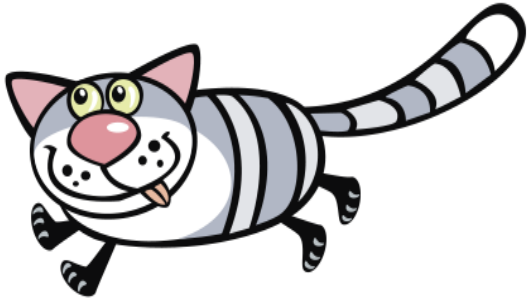

SAAT KAÇ ? 4

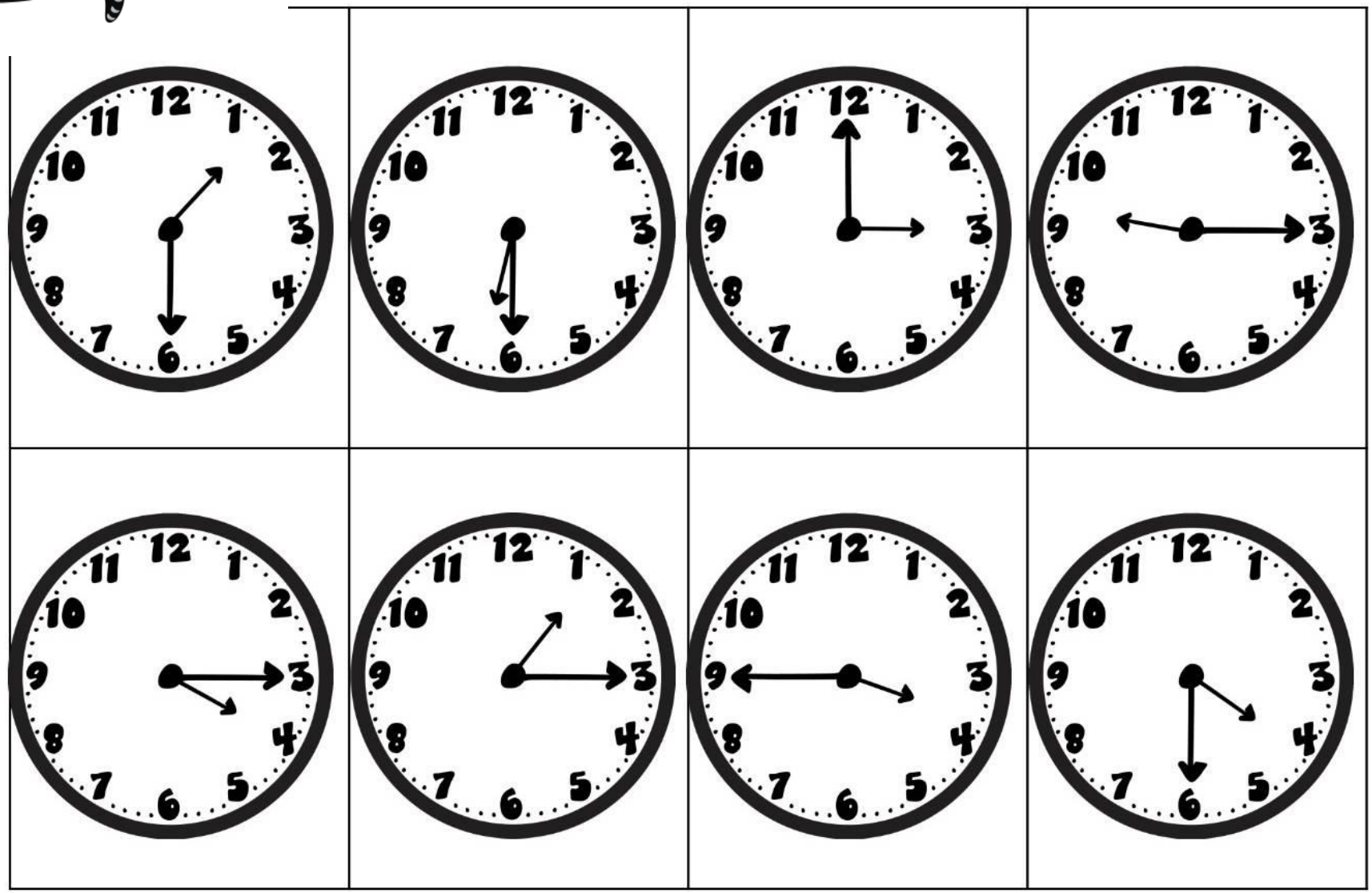

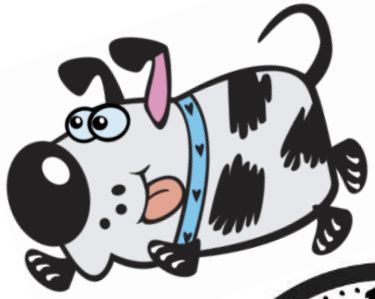

SAAT KAÇ ?

5

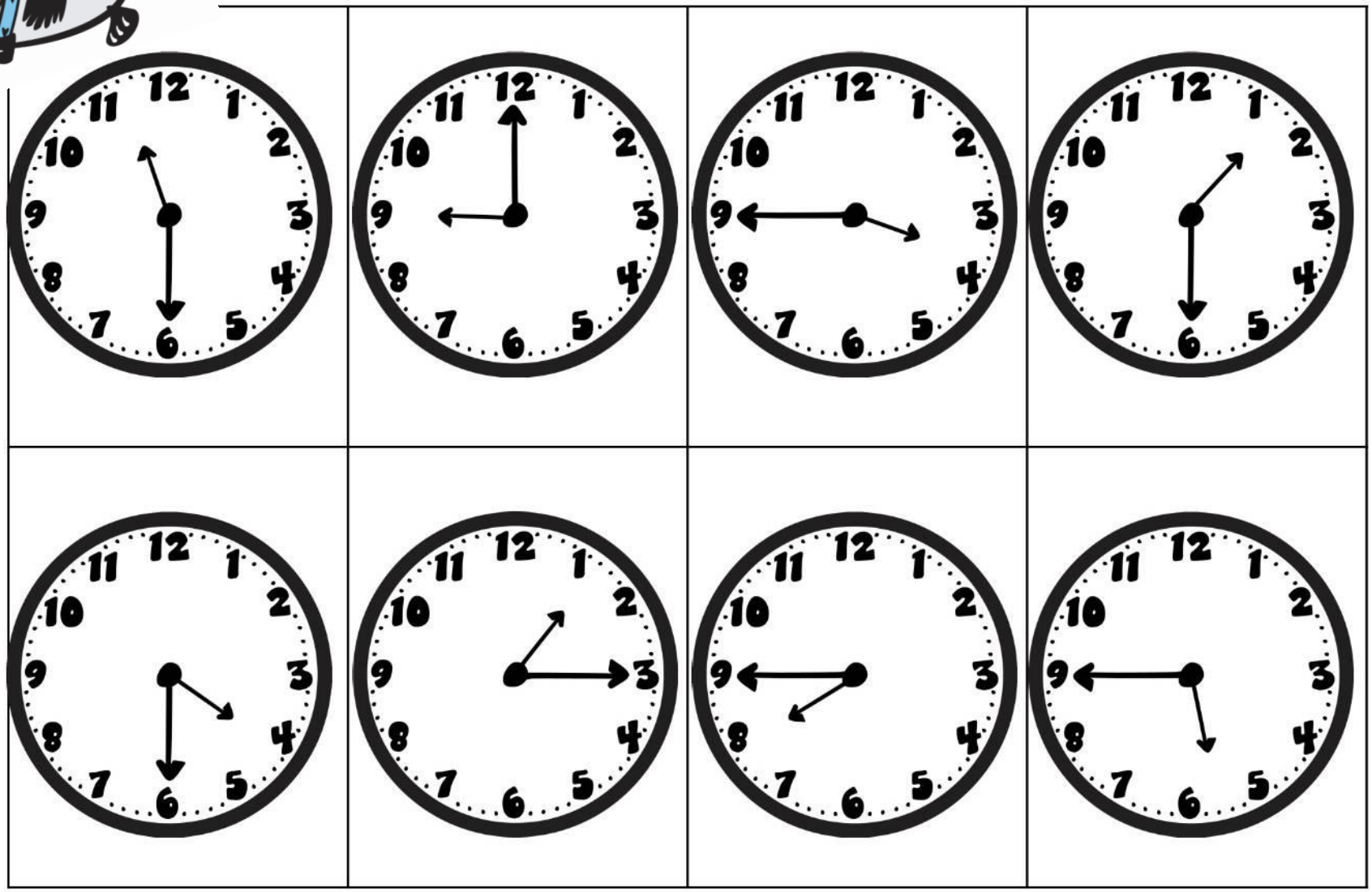