Çıkarma İşlemini Öğreniyorum

Aşağıdaki örneği inceleyelim. Diğer çalışmaları yapalım.

a)

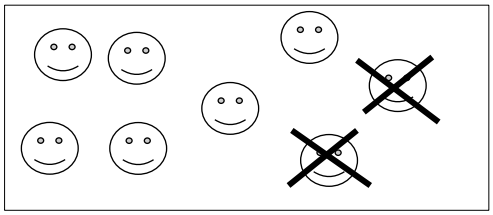

8 – 2 = 6

b)

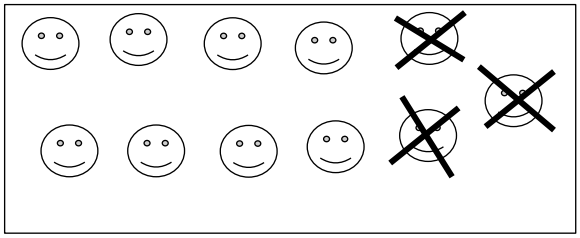

..... – ..... = ...

c)

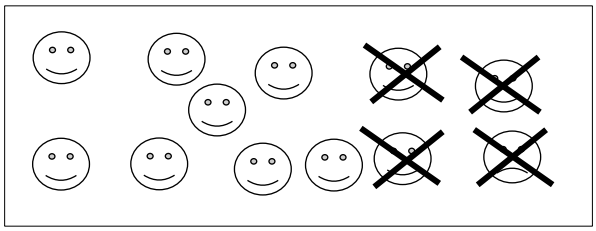

..... – ..... = ...

d)

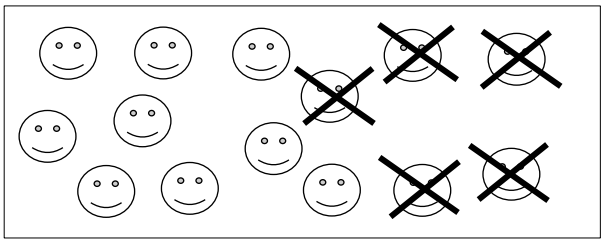

..... – ..... = ...

e)

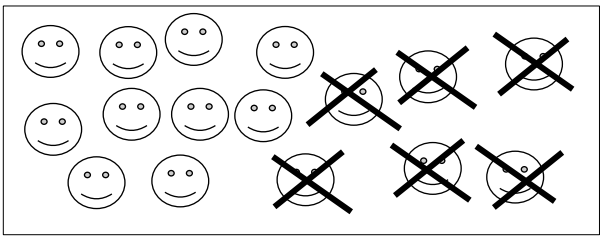

..... – ..... = ...

f)

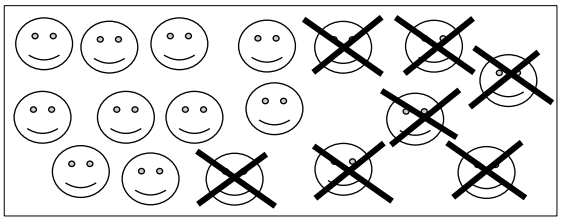

..... – ..... = ...

Ş.A