PARALARIMIZ

1 .

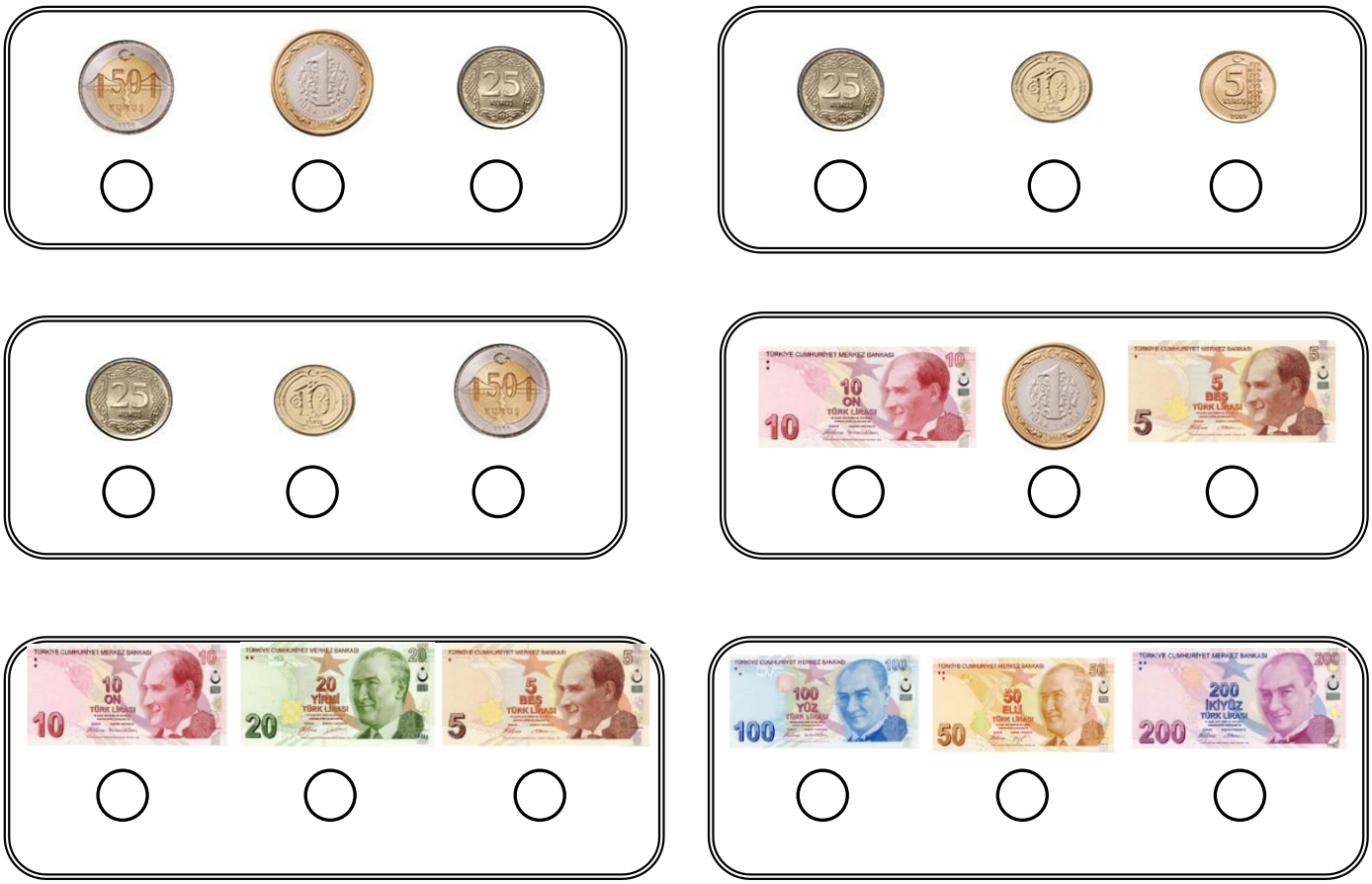

Etkinlik : Aşağıda gruplar halinde verilen paralardan değeri en fazla olanı işaretleyiniz.

1 .

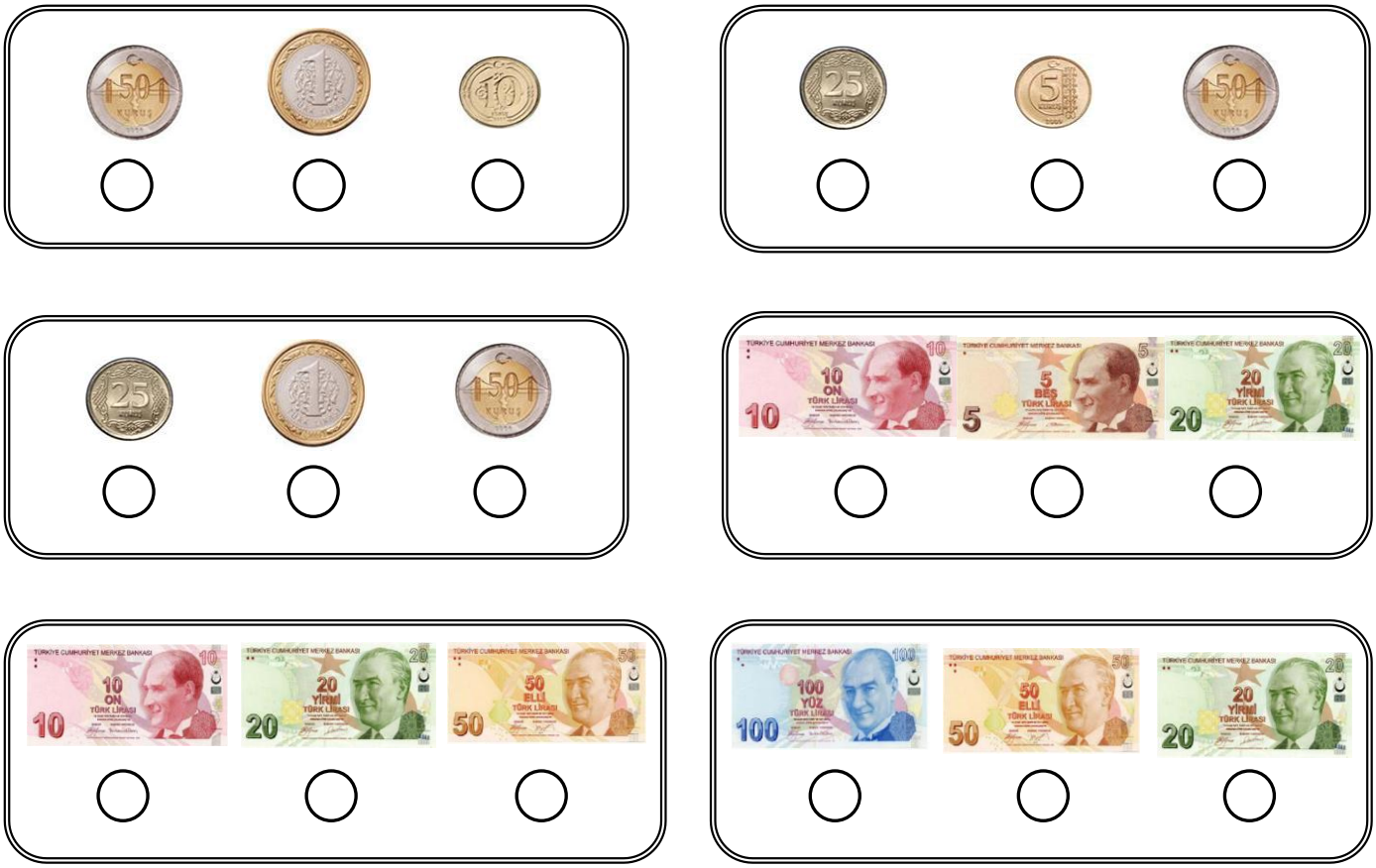

Etkinlik : Aşağıda gruplar halinde verilen paralardan değeri en az olanı işaretleyiniz.