Köşegenler ve üçgen çeşitleri

Kare ve dikdörtgenlerin köşegenleri çizerek örnekteki gibi gösterelim.

1

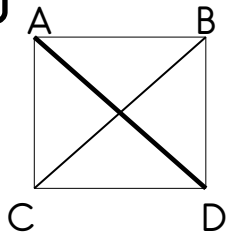

ACDB karesi

$[AD]$ ve $[CB]$ köşegenleri

2

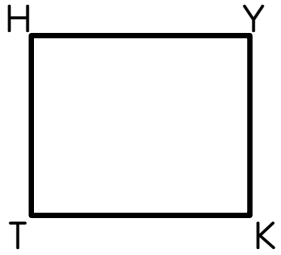

..... karesi

Köşegenler,

[ ] ,[ ]

3

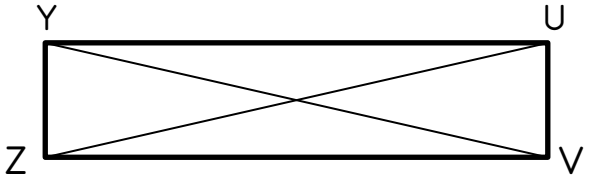

YZVU dikdörtgeni

$[YV]$,$[ZU]$ köşegenleri

4

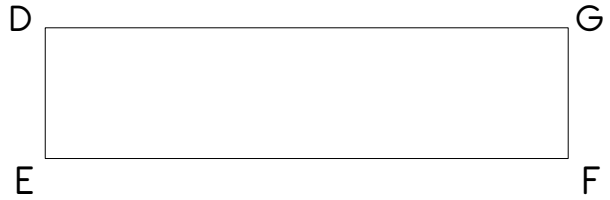

..... dikdörtgeni

[ ] ,[ ] köşegenleri

Kenarlarına göre üçgen çeşitleri

5

1.

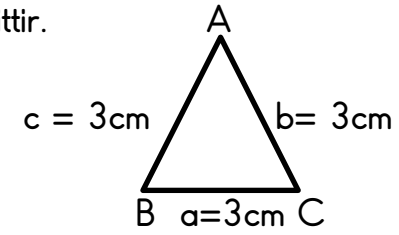

Eşkenar üçgen: Üç kenar uzunluğu birbirine eşittir.

$\triangle$ABC eşkenar üçgeni

$|AB|$ = c= 3 cm $|BC|$ =a= 3cm

$|CA|$ =b= 3cm

7

2.

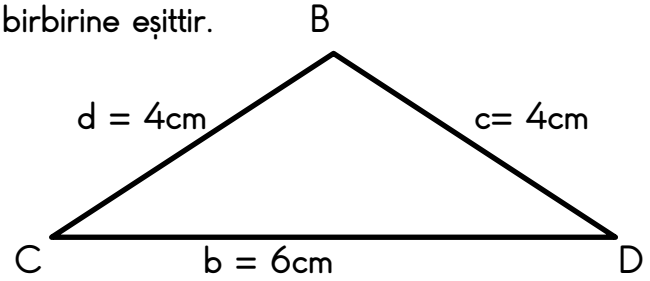

İkizkenar üçgen: iki kenar uzunluğu birbirine eşittir.

$\triangle$BCD ikizkenar üçgeni

$|BC|$ =d= 4 cm $|BD|$ =c = 4 cm

$|CD|$ =b = 6 cm

6

3.

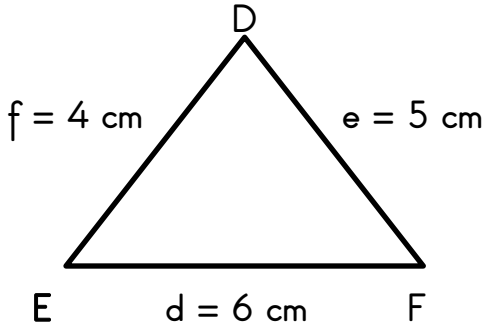

Çeşitkenar üçgen : Tüm kenar uzunlukları farklıdır.

$\triangle$DEF çeşitkenar üçgeni

$|DE|$ =f = 4 cm $|EF|$ = d = 6 cm

$|FD|$ =e = 5 cm